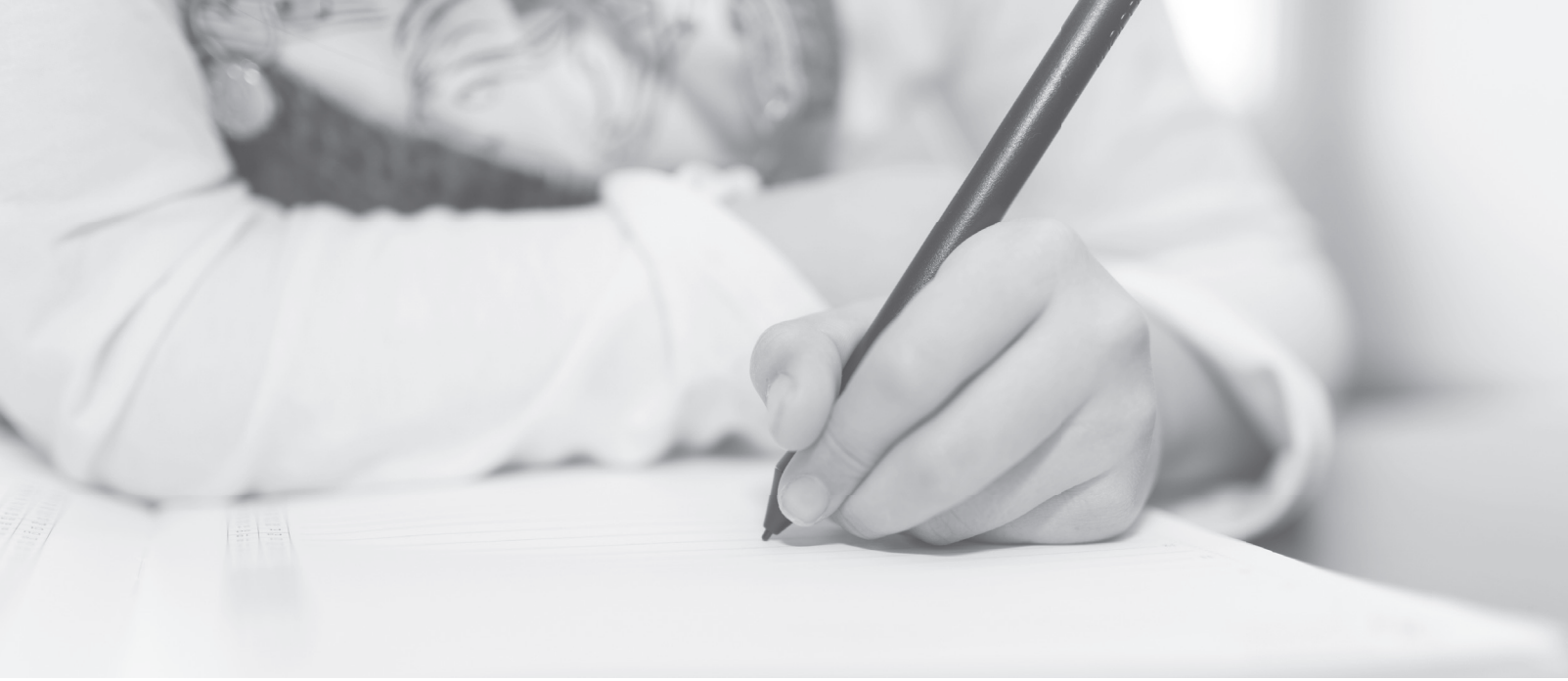

Practice Test 3

Reading Test

65 MINUTES, 52 QUESTIONS

Turn to Section 1 of your answer sheet to answer the questions in this section.

DIRECTIONS

Each passage or pair of passages below is followed by a number of questions. After reading each passage or pair, choose the best answer to each question based on what is stated or implied in the passage or passages and in any accompanying graphics (such as a table or graph).

Questions 1–10 are based on the following passage.

The passage that follows is adapted from an 1859 novel that follows the lives of both English and French characters during the French Revolution.

"You were very sound, Sydney, in the matter of those crown witnesses today. Every question told."

"I always am sound; am I not?"

Line 5 "I don't gainsay it. What has roughened your temper? Put some punch to it and smooth it again."

With a deprecatory grunt, Carton complied.

"The old Sydney Carton of old Shrewsbury School," said Stryver, nodding his head over him as he reviewed him in the present and the past, "the old seesaw Sydney. Up one minute and down the next; now in spirits and now in despondency!"

"Ah!" returned the other, sighing: "Yes! The same Sydney, with the same luck. Even then, I did exercises for other boys, and seldom did my own."

"And why not?"

"God knows. It was my way, I suppose."

"Carton," said his friend, squaring himself at him with a bullying air, as if the fire-grate had been the furnace in which sustained endeavour was forged, and the one delicate thing to be done for the old Sydney Carton of old Shrewsbury School was to shoulder him into it, "your way is, and always was, a lame way. You summon no energy and purpose. Look at me."

"Oh, botheration!" returned Sydney, with a lighter and more good-humoured laugh, "don't *you* be moral!"

"How have I done what I have done?" said Stryver; "how do I do what I do?"

"Partly through paying me to help you, I suppose. But it's not worth your while to apostrophise me, or the air, about it; what you want to do, you do. You were always in the front rank, and I was always behind."

"I had to get into the front rank; I was not born there, was I?"

"I was not present at the ceremony; but my opinion is you were," said Carton. At this, he laughed again, and they both laughed.

"Before Shrewsbury, and at Shrewsbury, and ever since Shrewsbury," pursued Carton, "you have fallen into your rank, and I have fallen into mine. You were always somewhere, and I was always nowhere."

"And whose fault was that?"

"Upon my soul, I am not sure that it was not yours. You were always driving and shouldering and passing, to that restless degree that I had no chance for my life but in rust and repose. It's a gloomy thing, however, to talk about one's own past, with the day breaking. Turn me in some other direction before I go."

"Well then! Pledge me to the pretty witness," said Stryver, holding up his glass. "Are you turned in a pleasant direction?"

"Pretty witness," he muttered, looking down into his glass. "I have had enough of witnesses today and tonight; who's your pretty witness?"

"The picturesque doctor's daughter, Miss Manette."

"*She* pretty?"

"Is she not?"

"No."

CONTINUE

"Why, man alive, she was the admiration of the whole Court!"

"Rot the admiration of the whole Court! Who made the Old Bailey a judge of beauty? She was a golden-haired doll!"

"Do you know, Sydney," said Mr. Stryver, looking at him with sharp eyes, and slowly drawing a hand across his florid face: "do you know, I rather thought, at the time, that you sympathized with the golden-haired doll, and were quick to see what happened to the golden-haired doll?"

"Quick to see what happened! If a girl, doll or no doll, swoons within a yard or two of a man's nose, he can see it without a perspective-glass. I pledge you, but I deny the beauty. And now I'll have no more drink; I'll get to bed."

When his host followed him out on the staircase with a candle, to light him down the stairs, the day was coldly looking in through its grimy windows. When he got out of the house, the air was cold and sad, the dull sky overcast, the river dark and dim, the whole scene like a lifeless desert. And wreaths of dust were spinning round and round before the morning blast, as if the desert-sand had risen far away, and the first spray of it in its advance had begun to overwhelm the city.

Climbing to a high chamber in a well of houses, he threw himself down in his clothes on a neglected bed, and its pillow was wet with wasted tears. Sadly, sadly, the sun rose; it rose upon no sadder sight than the man of good abilities and good emotions, incapable of their directed exercise, incapable of his own help and his own happiness, sensible of the blight on him, and resigning himself to let it eat him away.

1

The primary purpose of the passage as a whole is to

A) describe the history between Carton and Stryver.

B) characterize life at the Shrewsbury School.

C) reveal Carton's character.

D) show that Stryver has been exploiting Carton.

2

Based on the information in the passage, Carton is best characterized as

A) unsound.

B) mercurial.

C) unlucky.

D) imperceptive.

3

Which choice provides the best evidence for the answer to the previous question?

A) Lines 10–11 ("Up . . . despondency")

B) Lines 13–14 ("Even . . . own")

C) Lines 35–36 ("At this . . . laughed")

D) Lines 45–46 ("It's a . . . breaking")

4

As used in line 11, "spirits" most nearly means

A) soul.

B) liquor.

C) essence.

D) jubilation.

5

Based on lines 17–22 ("squaring himself….shoulder him into it"), it can be reasonably inferred that

A) Stryver is frustrated with Carton's behavior.

B) Stryver is planning to push Carton into the fireplace.

C) Stryver believes Carton to be comparatively older.

D) Stryver wishes to bully Carton as he did at Shrewsbury.

CONTINUE

6

The use of italics in line 55 primarily serves to emphasize Carton's

A) incredulity.

B) confusion.

C) annoyance.

D) affection.

7

The passage suggests which of the following about Stryver?

A) He is in love with Miss Manette.

B) He believes that Carton lacks the intelligence required to be successful.

C) He does not believe that Carton finds Miss Manette unattractive.

D) He was born into a wealthy family.

8

Which choice provides the best evidence for the answer to the previous question?

A) Lines 32–33 ("I had . . . I")

B) Line 41 ("And whose . . . that")

C) Lines 58–59 ("Why . . . Court")

D) Lines 63–68 ("Do you . . . doll")

9

In context, "desert" in line 79 refers to

A) Styver's cold demeanor.

B) London's landscape.

C) Carton's windows.

D) sunlit dunes.

10

The "tears" referred to in line 85 are "wasted" because

A) Miss Manette will never love Carton.

B) Carton is unlikely to change his ways.

C) Carton's home is one of squalor.

D) Stryver will continue to exploit Carton's labor.

CONTINUE

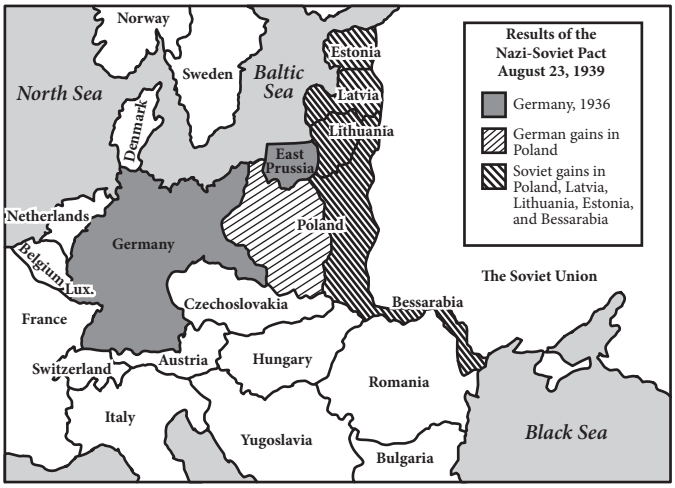

Diagram of Europe following the Nazi-Soviet Pact of 1939, also known as the Molotov-Ribbentrop Pact. Image adapted from CQ Researcher.

11

Questions 11–21 are based on the following passage and supplementary material.

This passage is adapted from Priit Vesilind, *The Singing Revolution.* © 2008 by Sky Films Incorporated.

By the end of 1939 Soviet troops had forced their way into garrisons in the Baltic states of Estonia, Latvia, and Lithuania. In 1940 the Soviets forcibly annexed the three Baltic states into the USSR. But in 1941 Hitler double-crossed Stalin: he launched an attack on the Soviet Union. The Baltic nations were caught in the middle of the treachery. In 1945, when the war ended, Estonia remained occupied by the Soviets.

After nearly 50 years of Soviet occupation, when agitations for independence came in the late 1980s, the protestors pointed back to the Molotov-Ribbentrop Pact, a secret non-aggression treaty between the Soviet Union and Nazi Germany. If the Kremlin were to acknowledge the existence of this protocol, they reasoned, it would be admitting that the Baltic States had no legal "marriage" with Moscow, but that these nations were forcibly abducted with the collusion of the world's most heinous fascist regime. So the occupied nations had every right to ask for their freedom, and with no need for a legal "divorce."

The Baltic states had been morally supported with the firm stand taken in 1940 by the United States not to recognize the legality of the forceful annexation of Estonia, Latvia, and Lithuania. But politics were effective only if the Estonians had some other leverage. A nation of barely one million, burdened with half a million foreign settlers and 100,000 Soviet troops, could not threaten the Soviet Union militarily or economically, so it had to do it with the force of its culture. Estonia had always been a nation of singers. Its wealth of folk songs gave rhythm to village life and work, and its earnest anthems often invoked the longing for self-determination. Estonians had lived for centuries in servitude, and the themes of their music were often grim: sorrow, slavery, soil, blood, birch forests, and sacrifice. But there was always hope in their hearts.

Early in their national awakening, about 140 years ago, Estonians established a history of mass song festivals, held when money and politics allowed—celebrations that would kindle and fortify the courage to express their love of language and nation, and their reluctance to be absorbed by anyone. The festivals were a nationwide phenomenon, as were similar festivals held in Latvia and Lithuania.

In Tallinn the massive modern song stage held some 30,000 singers and the outdoor amphitheater could accommodate as many as 300,000. Often, 30 percent of all Estonians would be there—at a single concert. During the Soviet years the festivals were forced to pay tribute to Communist icons and the solidarity of the Soviet peoples. Choirs from other parts of the vast empire would come and all would whip up a rousing tribute to Stalin or Lenin. To these mandatory performances Estonians would introduce patriotic songs disguised as love songs or folk music. An unofficial national anthem, by the popular choir director Gustav Ernesaks, established itself in 1947, and survived the entire Soviet occupation despite a serious attempt by officials to eliminate it in 1969.

By the late 1980s the nation was simmering. A movement of young historians was already defying Soviet authority in speeches that laid history bare under the cover of Gorbachev's policy of glasnost, or "free speech." And the burden of protest songs had passed to rock-and-rollers, young men whose energized patriotic tunes blared from every radio.

Momentum built to a crescendo in the summer of 1988 when a rock concert in Tallinn's Old Town spilled into the Song Festival grounds and massive crowds gathered for six straight nights to lift arms, sway in unison, and sing patriotic songs. Emboldened, Estonians brought out forbidden blue-and-black-and-white national flags, some from attics and basements where they had been hidden since 1940. Shockingly, no one stopped them. For the finale of these "Night Song Festivals" more than 200,000 Estonians gathered.

This was the heart of "The Singing Revolution," a spontaneous, non-violent, but powerful political movement that united Estonians with poetry and music. After that there was no backing up. Sedition hung in the wind, waiting to be denied.

CONTINUE

The point of view from which the passage is written is best described as

A) condemnatory of the Soviet Union's treacherous actions.

B) sympathetic to the Baltic states' struggle for freedom.

C) dismissive of the idea of non-violent revolution.

D) conflicted about the underlying cause of the revolution.

12

As used in line 18, "collusion" most nearly means

A) conspiracy.

B) impact.

C) separation.

D) danger.

13

In lines 33–36, the author draws a distinction between

A) the tone of Estonian songs and the people's true feelings.

B) the themes of Estonian folk songs and anthems.

C) the military strength of Estonia and that of the Soviet Union.

D) song festivals in Estonia and those in Latvia and Lithuania.

14

In the context of the passage, the phrase "their reluctance to be absorbed" suggests that Estonians

A) refused to speak Russian with the many foreigners settlers in Estonia.

B) wanted to have an independent nation.

C) worked to ensure their culture stayed distinct from those of the other Baltic states.

D) were unwilling to devote the amount of concentration to song festivals that the Soviets demanded.

15

The author includes statistics about the size of the song stage in Tallinn (lines 47–49) primarily to

A) provide a sense of how large the amphitheater is.

B) indicate the popularity of the tributes to Stalin and Lenin.

C) compare the size to that of similar stages in Latvia and Lithuania.

D) illustrate the wide appeal of the mass song festivals in Estonia.

CONTINUE

16

As used in line 66, "burden" most nearly means

A) weight.

B) travail.

C) responsibility.

D) need.

17

The primary rhetorical effect of the last sentence of the passage is to

A) convey the sense of dread that hung over Estonia at the height of the Singing Revolution.

B) indicate the depth of disagreement between violent and non-violent revolutionaries.

C) show how crucial music and poetry were to Estonia's fight for independence.

D) communicate the sense of optimistic tension that Estonians felt after the Night Song Festivals.

18

Which of the following does the passage suggest about Estonia's relation to the Soviet Union?

A) Estonia had a richer cultural tradition of singing than the Soviet Union had.

B) Estonia had the political leverage necessary to free itself from the Soviet Union.

C) Estonia was smaller and weaker than the Soviet Union, making violent revolution impractical.

D) Estonia held song festivals during the Soviet occupation primarily to pay tribute to Communist icons.

19

The author implies which of the following about Estonian song festivals?

A) They afforded Estonians a medium through which national and cultural pride could be expressed.

B) They were started during the Soviet occupation to preserve Estonian culture and language.

C) They were unique in size and format to the country where they were founded.

D) They provided an opportunity to sing songs that were more uplifting than those sung while working.

20

Which choice provides the best evidence for the answer to the previous question?

A) Lines 19–21 ("So . . . 'divorce'")

B) Lines 44–46 ("The festivals . . . Lithuania")

C) Line 62 ("By the late . . . simmering")

D) Lines 79–82 ("This . . . music")

21

Which of the following claims is supported by the diagram?

A) In the 1939 pact, Germany gained the entirety of Poland.

B) The Soviet Union doubled in size after the pact.

C) Lithuania and Estonia are contiguous countries.

D) The Soviet Union's gains stretched from the Baltic Sea to the Black Sea.

CONTINUE

Questions 22–31 are based on the following passage.

This passage is an excerpt adapted from a speech given in 1917 by American Senator Robert LaFollette. In the speech, LaFollette explains the special importance of free speech during times of war and the relation between free speech and democratic governance.

Since the declaration of war the triumphant war press has pursued those Senators and Representations who voted against war with malicious falsehood and recklessly libelous attacks, going to the extreme limit of charging them with treason against their country.

I have in my possession numerous affidavits establishing the fact that people are being unlawfully arrested, thrown into jail, held incommunicado for days, only to be eventually discharged without ever having been taken into court, because they have committed no crime. Private residences are being invaded, loyal citizens of undoubted integrity and probity arrested, cross-examined, and the most sacred constitutional rights guaranteed to every American citizen are being violated.

It appears to be the purpose of those conducting this campaign to throw the country into a state of terror, to coerce public opinion, to stifle criticism, and suppress discussion of the great issues involved in this war.

I think all men recognize that in time of war the citizen must surrender some rights for the common good which he is entitled to enjoy in time of peace. But sir, the right to control their own Government according to constitutional forms is not one of the rights that the citizens of this country are called upon to surrender in time of war.

Rather in time of war the citizen must be more alert to the preservation of his right to control his Government. He must be most watchful of the encroachment of the military upon the civil power. He must beware of those precedents in support of arbitrary action by administrative officials, which excused on the plea of necessity in war time, become the fixed rule when the necessity has passed and normal conditions have been restored.

More than all, the citizen and his representative in Congress in time of war must maintain his right of free speech. More than in times of peace it is necessary that the channels for free public discussion of governmental policies shall be open and unclogged. I believe, Mr. President, that I am now touching upon the most important question in this country today—and that is the right of the citizens of this country and their representatives in Congress to discuss in an orderly way frankly and publicly and without fear, from the platform and through the press, every important phase of this war; its causes, the manner in which it should be conducted, and the terms upon which peace should be made. I am contending, Mr. President, for the great fundamental right of the sovereign people of this country to make their voice heard and have that voice heeded upon the great questions arising out of this war, including not only how the war shall be prosecuted but the conditions upon which it may be terminated with a due regard for the rights and the honor of this Nation and the interests of humanity.

I am contending for this right because the exercise of it is necessary to the welfare, to the existence, of this Government to the successful conduct of this war, and to a peace which shall be enduring and for the best interest of this country.

Suppose success attends the attempt to stifle all discussion of the issues of this war, all discussion of the terms upon which it should be concluded, all discussion of the objects and purposes to be accomplished by it, and concede the demand of the war-mad press and war extremists that they monopolize the right of public utterance upon these questions unchallenged, what think you would be the consequences to this country not only during the war but after the war?

It is no answer to say that when the war is over the citizen may once more resume his rights and feel some security in his liberty and his person. As I have already tried to point out, now is precisely the time when the country needs the counsel of all its citizens. In time of war even more than in time of peace, whether citizens happen to agree with the ruling administration or not, these precious fundamental personal rights—free speech, free press, and right of assemblage so explicitly and emphatically guaranteed by the Constitution should be maintained inviolable.

CONTINUE

22

The position that LaFollette takes is best described as

A) a law-maker suggesting a new piece of legislation.

B) an impartial observer arbitrating a legal issue.

C) a dissenter arguing for a cause.

D) a pacifist arguing against international conflicts.

23

In the passage, LaFollette draws a distinction between

A) rights that are appropriately and inappropriately sacrificed during war.

B) moments when free speech is and is not necessary.

C) just wars and wars sought for economic interest.

D) the interests of the Nation and the interests of humanity.

24

Which choice provides the best evidence for the answer to the previous question?

A) Lines 6–11 ("I have . . . crime")

B) Lines 21–27 ("I think . . . war")

C) Lines 30–31 ("He must . . . power")

D) Lines 50–57 ("I am . . . humanity")

25

As used in line 8, "incommunicado" most nearly means

A) justified.

B) sequestered.

C) luxurious.

D) available.

26

Lines 32–36 suggest that

A) some rights are necessarily given up during war time.

B) restrictions on civil powers are always arbitrary.

C) the Government must be watchful of the military.

D) temporary restrictions may become permanent.

27

Based on the information in the passage, citizen governance is necessary in all of the following situations EXCEPT

A) electing legislators and executives.

B) negotiating a peace treaty.

C) declarations of war.

D) decisions about military strategy.

28

The principal rhetorical effect of the phrase in lines 48–50, ("its causes . . . made") is to

A) argue against granting free speech during war by emphasizing the difficulties faced by the military and the President.

B) suggest the numerous points at which citizens should exercise their free speech during times of war.

C) discuss three reasons why members of the press are currently unable to speak frankly without fear.

D) show that LaFollette believes that the citizens understand the dynamics of war far better than the President.

29

Which choice provides the best evidence for the answer to the previous question?

A) Lines 11–15 ("Private . . . violated")

B) Lines 16–20 ("It appears . . . war")

C) Lines 30–36 ("He must . . . restored")

D) Lines 37–41 ("More than . . . unclogged")

CONTINUE

30

The author's attitude toward "the attempt to stifle" (line 63) can be described as

A) sympathetic.

B) apathetic.

C) frustrated.

D) morose.

31

As used in line 83, "inviolable" most nearly means

A) secretly.

B) freely.

C) unbreakable.

D) personally.

CONTINUE

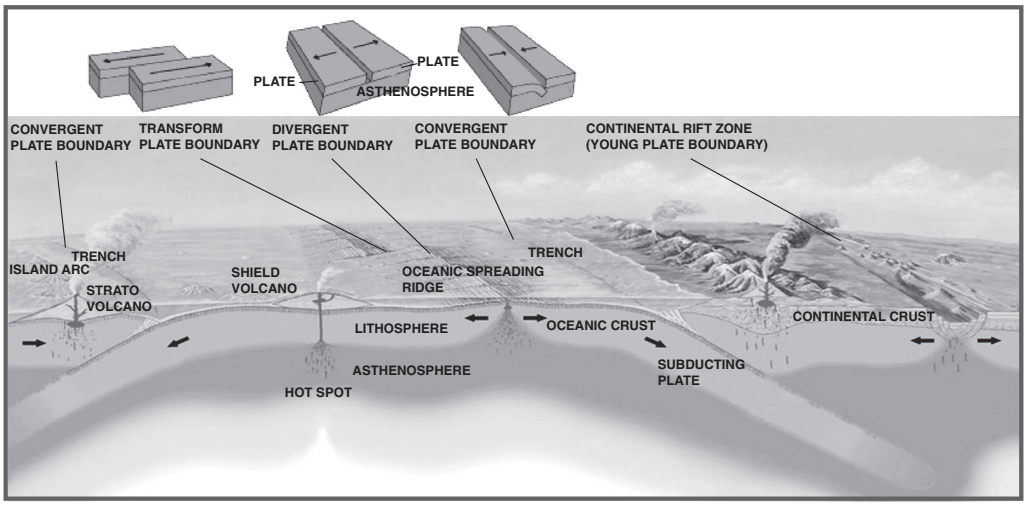

Questions 32–41 are based on the following passage and supplementary material.

The following is from a passage about continental drift and plate tectonics from *Science World*.

By 1965, investigations led to the proposal that Earth's surface was broken into seven large plates and several smaller plates. It was further suggested that these plates are rigid, and that their boundaries are marked by earthquakes and volcanic activity. In recent years, satellite pictures have documented the existence of plate boundaries. An especially visible example is the San Andreas Fault in California.

Plates interact with one another at their boundaries by moving toward, away, or alongside each other. Faults are examples of boundaries where two plates slide horizontally past each other. Mid-ocean ridges mark boundaries where plates are forced apart as new ocean floor is being created between them. Mountains, volcanic-island arcs, and ocean trenches occur at the boundaries where plates are colliding, causing one plate to slide beneath the other. The network of crustal plates and the geologic activity caused by their movement is referred to as *plate tectonics*.

The original continental-drift theory suggested that continents plowed through the ocean floor like ships. Plate tectonics, on the other hand, holds that continents are carried along together with the surrounding seabed in huge plates—much like rafts frozen into the ice on a flowing stream.

There are several major plates. The North American plate comprises North America and the western half of the North Atlantic seafloor. The South American plate includes South America east to the Mid-Atlantic Ridge. The African plate contains Africa and its surrounding seafloor. The Antarctic plate has Antarctica and surrounding seafloor. The Eurasian plate includes Europe, Asia, and nearby seafloor. The Pacific plate underlies the Pacific Ocean. Recently, an international team of geologists and other researchers analyzing seafloor measurements discovered that what was classified as the Indo-Australian plate may actually be two separate plates—one with the Indian subcontinent and the adjacent seabed, and the other with Australia and surrounding waters.

Scientists believe that, in addition to the great, slow convection currents that carry plates about Earth, there are also smaller, rapidly rising *mantle plumes*, columns of hot material rising from deep within Earth. (Earth is believed to be composed of an inner solid core, a middle mantle, and an outer crust.) These plumes of molten rock, often called *hot spots*, rise and erupt through the crust of a moving plate.

Most of the isolated mid-plate volcanoes, such as those of Hawaii and Yellowstone, lie at one end of a line of extinct volcanoes that grow steadily older with distance from the active center. Hawaii's Mauna Loa is at the extreme southeastern end of the rest of the Hawaiian island chain. The volcanoes in this chain become steadily older and less active to the northeast. Likewise, Yellowstone's hot springs and geysers are at the eastern end of a line of extinct volcanoes that extend into Idaho. Such a line of volcanoes suggests that the crust of Earth is passing over a hot spot, or hot spots, in the deeper mantle. As the crustal plate moves, the hot spot "punches" up a line of volcanic and hot-spring activity.

Indeed, the motions of the Pacific plate are compatible with the direction of the Hawaiian chain and the ages of its volcanic islands. Plate motion has slowly moved the volcanic islands away from the hot spot that created them. In other words, the Hawaiian island chain traces the motion of the Pacific plate.

As molten rock flows up along the mid-ocean ridges to create new seafloor, the lava flows more abundantly in certain spots, producing volcanic islands. Scientists believe that these places of abundant lava flow may be hot spots that occur between two separating plates. Two such plates underlie the large, highly volcanic island of Iceland, which straddles the Mid-Atlantic Ridge. On one side is the North American plate; on the other, the Eurasian plate. Similarly, ridges extend from the active volcanic island of Tristan da Cunha westward to South America and eastward to Africa. Some geologists propose that, although such hot spots do not actually move plates, they may mark weak points in the mantle, which in turn help determine the lines along which plates fracture and separate.

Hot spots of volcanic activity often occur at the junction where plates collide. Examples are the volcanic Azores, which arise where the North American, Eurasian, and African plates meet. Another—Macquarie Island, south of New Zealand—marks the meeting point for the Pacific, Antarctic, and Indo-Australian plates. These hot spots may be fueled in part by plate collision.

CONTINUE

This image shows the three main types of plate boundaries: divergent, convergent, and transform. Image adapted from the U.S. Geological Survey.

32

Based on the information in the passage it can be reasonably inferred that

A) geological theories are only proven with the help of technological advances.

B) improvements in satellite technology advanced plate tectonics theory.

C) the plate tectonics theory was created in 1965.

D) the San Andreas Fault proved the veracity of plate tectonics theory.

33

In the third paragraph (lines 20–25), what is the distinction the author draws between continental-drift theory and plate tectonics?

A) Fluidity versus immobility

B) Drifting along versus pushing with purpose

C) Moving through versus moving with

D) Sailing on oceans versus rafting through streams

34

As used in line 42, "convection" most nearly means

A) liquefying.

B) melting.

C) mobilizing.

D) transferring.

35

In line 56, what is the most likely reason the author introduces Yellowstone's hot springs?

A) As an example of a mid-plate volcano

B) As proof that plates slide past each other

C) As support for an opposing theory

D) As an example of a mid-ocean ridge

36

Which choice provides the best evidence for the answer to the previous question?

A) Lines 3–5 ("It was . . . activity")

B) Lines 54–55 ("The volcanoes . . . northeast")

C) Lines 60–62 ("As the . . . activity")

D) Lines 65–67 ("Plate . . . them")

CONTINUE

37

As used in line 64, "compatible" most nearly means

A) consistent.

B) adaptable.

C) opposed.

D) skewed.

38

What is the most likely reason the author mentions Iceland?

A) To offer an example of an island created at a mid-ocean ridge

B) To show a contrast between an island and a continent

C) To prove that an island can also be a volcano

D) To assert that the Mid-Atlantic Ridge connects two plates

39

Which choice provides the best evidence for the answer to the previous question?

A) Lines 9–12 ("Plates . . . other")

B) Lines 41–44 ("Scientists . . . Earth")

C) Lines 49–52 ("Most . . . center")

D) Lines 69–72 ("As . . . islands")

40

The principal rhetorical purpose of the phrase "Some geologists . . . separate" (lines 80–84) is to

A) suggest that scientists are still investigating plate tectonic theory.

B) emphasize the lack of data supporting how fractures separate.

C) reveal that some scientists disagree with the major tenets of plate tectonics.

D) expose a weakness in the continental-drift theory.

41

It can be reasonably inferred from information in the passage and the diagram that

A) continental rift zones always occur beside the ocean.

B) hot spots are molten plumes that travel through the lithosphere to the surface.

C) mid-ocean ridges are caused by the presence of subducting plates.

D) oceanic crust is more rigid than continental crust.

CONTINUE

Questions 42–52 are based on the following passages.

Passage 1 is adapted from Theodore S. Melis, Ed., "Effects of Three High-Flow Experiments on the Colorado River Ecosystem Downstream from Glen Canyon Dam, Arizona," published in 2011 by the U.S. Geological Survey. Passage 2 is adapted from Paul E. Grams, "A Sand Budget for Marble Canyon, Arizona—Implications for Long-Term Monitoring of Sand Storage Change," published in 2013 by the U.S. Geological Survey.

Passage 1

At the time Glen Canyon Dam was constructed (1956–63), little consideration was given to how dam operations might affect downstream resources in Grand Canyon National Park. In fact, the dam was completed before enactment of the National Environmental Policy Act of 1969 and the Endangered Species Act of 1973. By the late 1950s, public values began to shift, and throughout the 1960s and 1970s recognition of the environmental consequences of Glen Canyon Dam and its operation grew. National Park Service and U.S. Geological Survey scientists and river recreationists observed the physical transformation of the river in Grand Canyon, including the loss of large beaches used for camping, narrowing of rapids so as to reduce navigability, and changes in the distribution and composition of riparian vegetation. The humpback chub and Colorado pikeminnow, species found only in the Colorado River Basin, were listed as endangered in 1967 by the U.S. Fish and Wildlife Service, which concluded in 1978 that the dam and its operation jeopardized the continued existence of humpback chub in Grand Canyon.

Annual spring snowmelt floods were the defining attribute of the pre-dam flow regime. Before the Colorado River was regulated by dams, streamflow gradually increased from mid-December to March, precipitously increased in April and May, and reached its peak in early June.

Pre-dam floods disturbed the aquatic ecosystem, and native fish species developed strategies to survive periods when the velocity in the main part of the channel was high and large amounts of suspended sediment were being transported. For example, several of the native fish species share unusual body shapes, including a large adult body size, small depressed skulls, large humps on their backs, and small eyes, which presumably developed as adaptations to life in a turbid and seasonably variable riverine environment. Sandbars, riverbanks, and their accompanying aquatic habitats were reshaped during floods. Additionally, the increased elevation of the river surface during floods provided water to native riparian vegetation otherwise principally dependent on precipitation.

Passage 2

Decline in the size and abundance of sandbars since the pre-Glen Canyon Dam era has been documented by analysis of old aerial and ground-level photographs and by topographic surveys that began in the mid-1970s. Scientists have estimated that sandbar area in the upstream 100 miles of Glen, Marble, and Grand Canyons was 25 percent less in 2000 than in average pre-dam years. This decline occurred because releases of water from Lake Powell are virtually free of sediment. The tributaries that enter the Colorado River downstream from the dam supply only a fraction of the pre-dam sand supply, and the capacity of the post-dam river to transport that sand greatly exceeds this limited supply. Normal dam operations, therefore, tend to erode, rather than build, sandbars.

By experimentation, scientists have learned that controlled floods, if released from the reservoir immediately following large inputs of sand from tributaries, can build sandbars. These sandbars are built during controlled floods when sand is carried from the riverbed and temporarily suspended at high concentration in the flow. The suspended sand is transported into eddies where it is then deposited in areas of low stream-flow velocity. Sandbars enlarged by this process provide larger camping beaches for river-rafting trips and create backwater habitats used by native fish. Newly deposited sandbars also provide areas for riparian vegetation to grow and are a source of windblown sand. Windblown sand carried upslope from sandbars helps to cover and potentially preserve some of the culturally significant archeological sites in Grand Canyon.

Scientists have also learned that controlled floods may erode sandbars if the concentration of suspended sand during a controlled flood is too low. The concentration of sand during a flood is directly proportional to the amount of the riverbed covered by sand and the size of that sand. Higher concentrations of suspended sand occur when the sand is relatively

CONTINUE

fine and large amounts of the riverbed are covered by
85 sand. These findings are incorporated in the current reservoir-release management strategy for Glen Canyon Dam, which involves releasing controlled floods—administratively referred to as High Flow Experiments (HFEs)—whenever the Paria River
90 has recently delivered large amounts of sand to the Colorado River. The magnitude and duration of the controlled floods is adjusted to transport just the amount of sand that has recently been delivered from the Paria River.

42

The author of Passage 1 most likely believes that the Glen Canyon Dam

A) is a useful tool for managing scarce water resources.

B) was built with a lack of foresight.

C) has decimated native fish populations.

D) has had a calming effect on the aquatic ecosystem.

43

Which choice provides the best evidence for the answer to the previous question?

A) Lines 1–4 ("At the time . . . Park")

B) Lines 17–23 ("The humpback . . . Canyon")

C) Lines 24–25 ("Annual . . . regime")

D) Lines 30–34 ("Pre-dam floods . . . transported")

44

The author of Passage 1 mentions scientists and river recreationists primarily to

A) provide support for the idea that the post-dam river looks drastically different.

B) draw a contrast between scientific observations and casual observations of river conditions.

C) emphasize the spirit of collaboration between the science community and the public in conservation efforts.

D) prove that the Glen Canyon Dam has had a ruinous effect on the river.

45

Passage 1 suggests that the humpback chub

A) is now extinct in the Grand Canyon.

B) has a small, depressed skull.

C) can survive in changing environments.

D) thrives in high velocity river channels.

46

As used in line 25, "regime" most nearly means

A) government.

B) tenure.

C) system.

D) management.

47

As used in line 65, "suspended" most nearly means

A) stopped.

B) mixed.

C) withheld.

D) hanging.

48

It is reasonable to conclude that controlled floods

A) successfully simulate pre-dam snowmelt floods.

B) contain large amounts of suspended sediment.

C) may be detrimental to the health of the Colorado River.

D) should be done during the months that snowmelt floods typically occur.

CONTINUE

49

Which choice provides the best evidence for the answer to the previous question?

A) Lines 58–59 ("Normal . . . sandbars")

B) Lines 66–68 ("The suspended . . . velocity")

C) Lines 71–73 ("Newly . . . sand")

D) Lines 77–79 ("Scientists . . . low")

50

The author of Passage 1 would most likely respond to the High Flow Experiments described in Passage 2 by

A) appreciating the efforts of scientists to maintain the sand supply below the dam.

B) warning of the calamity of interfering with the river ecosystem.

C) questioning the ability of controlled floods to build up sandbars.

D) worrying that reshaped habitats will harm native fish.

51

Which of the following best describes the structure of the two passages?

A) Passage 1 introduces a problem, and Passage 2 proposes a solution to the problem.

B) Passage 1 offers a historical discussion, and Passage 2 describes the implications of a scientific practice.

C) Passage 1 gives background information, and Passage 2 details recent changes.

D) Passage 1 describes an experiment, and Passage 2 offers suggestions for future action.

52

Which of the following statements is true of Passage 1, but not of Passage 2?

A) The passage gives details of scientific studies conducted on the river.

B) The passage offers documented evidence of topographic change in the river.

C) The passage indicates the importance of floods to the river ecosystem.

D) The passage gives specific examples of species affected by the dam.

STOP

If you finish before time is called, you may check your work on this section only.
Do not turn to any other section in the test.

Writing and Language Test

35 MINUTES, 44 QUESTIONS

Turn to Section 2 of your answer sheet to answer the questions in this section.

DIRECTIONS

Each passage below is accompanied by a number of questions. For some questions, you will consider how the passage might be revised to improve the expression of ideas. For other questions, you will consider how the passage might be edited to correct errors in sentence structure, usage, or punctuation. A passage or a question may be accompanied by one or more graphics (such as a table or graph) that you will consider as you make revising and editing decisions.

Some questions will direct you to an underlined portion of a passage. Other questions will direct you to a location in a passage or ask you to think about the passage as a whole.

After reading each passage, choose the answer to each question that most effectively improves the quality of writing in the passage or that makes the passage conform to the conventions of standard written English. Many questions include a "NO CHANGE" option. Choose that option if you think the best choice is to leave the relevant portion of the passage as it is.

Questions 1–11 are based on the following passage.

And Justice for All

Her father got her the job. Amanda was between semesters at college, and her **1** work at the mall wouldn't do much for her when she got out of school. It was time to do something more serious, something that meant more to her. Many of her friends were getting internships in the city, working for this or that publishing house or TV studio. Amanda, however, wanted something different. She would start applying to law schools **2** soon and she wanted to know what the law looked like in action.

1

A) NO CHANGE
B) work, at the mall, wouldn't do much for her when
C) work at the mall wouldn't do much for her, when
D) work, at the mall, wouldn't do much for her, when

2

A) NO CHANGE
B) soon and,
C) soon, and
D) soon,

CONTINUE

Fortunately, her dad knew someone from high school, a friend **3** named Ellen, who had then gone on to study at Duke University. It was a thankless job, and although the Department building itself covered almost one hundred acres (in New York City, there was an entire island devoted to it), no one paid the Department of Corrections much mind. Most people never come near a jail cell, so **4** it's easy for them to dismiss inmates as totally removed from society.

[1] At the Department, however, Amanda learned about prisoners' rights. [2] Or, by the same token, when was the use of force appropriate from the officers? [3] There is a clear provision in the Constitution that prohibits "cruel and unusual punishment." [4] The meaning of these four words **5** were nowhere more ambiguous than in prisons. [5] Everyone within these walls had been convicted of a crime and was now paying **6** they're debt to society, but how could a government ensure that the place would deliver the "reform" in a reformatory or the "penitence" in a penitentiary?

3

Which of the following true statements contains information most in keeping with the main idea of this passage?

A) NO CHANGE

B) who had gone on to law school and now worked at the County Department of Corrections.

C) with whom he had not spoken in twenty-five years, though with whom he still felt very close.

D) DELETE the underlined portion.

4

Which of the following best concludes this paragraph by reinforcing ideas presented in this sentence and the preceding one?

A) NO CHANGE

B) people often know literally nothing about prison life, though they are endlessly fascinated.

C) movie studios are famous for their sordid but often wrong depictions of prison life.

D) incarceration rates in the United States are some of the highest in the world.

5

A) NO CHANGE

B) have been

C) are

D) is

6

A) NO CHANGE

B) their

C) there

D) his or her

CONTINUE

[6] Should inmates with, for example, mental illnesses be treated differently from others? 7

While Amanda did not gain any answers from her summer at the Department of Corrections, she 8 gathered together a whole new set of questions. She had uncovered questions and conundrums about the prison system itself, but she had begun to see prisoners' rights as central to the question of free rights as well. She began to wonder exactly what it was that a government owed its people and how much freedom was too much. Her internship that summer made her realize that politics and the law 9 was a living thing. As she applied to law schools the following fall, Amanda wrote passionately about what she had uncovered. "Although law has long been considered a profession of privilege and prestige," she concluded her essay, "I have seen firsthand how it affects the lives of all of us. We may believe that we never come into contact with the 10 law; however, it is written into everything around us, including how we see ourselves."

7

In the sequence of the paragraph, the best placement for sentence 2 would be

A) where it is now.
B) before sentence 1.
C) after sentence 3.
D) after sentence 6.

8

A) NO CHANGE
B) gathered up
C) collected up
D) gathered

9

A) NO CHANGE
B) were living things.
C) was a thing that was alive.
D) were things that were living.

10

A) NO CHANGE
B) law, however
C) law, however;
D) law, however,

CONTINUE

Question 11 asks about the previous passage as a whole.

Think about the previous passage as a whole as you answer question 11.

11

Suppose the writer's goal had been to write an essay that criticizes the American justice system. Would this essay fulfill that goal?

A) Yes, because it refers to much of what Amanda learns as "conundrums."

B) Yes, because it shows that the U.S. justice system has some problems.

C) No, because it tells the story of one person becoming interested in the justice system.

D) No, because it suggests that working in the justice system inspired one person's entire career.

CONTINUE

Questions 12–22 are based on the following passage and supplementary material.

Alexander's Empire of Culture

Alexander the Great is a name known to all, but not all know the extent of Alexander's accomplishments. Now that the study of the "classics" (mainly Roman and Greek civilizations) has **12** disappeared both from high-school and college curricula, Alexander the Great's legend is not on the tongue of every schoolboy, though his accomplishments have not **13** diminished for all that.

Alexander was born in Pella, Macedonia, in 356 BCE. His father, King Philip II, a strong military king **14** in his own write, believed that his son was born part man and part god. Alexander came to cultivate the image himself, bolstered by his keen intellect and learning, quickened in part by his tutor, the great Greek philosopher Aristotle. Pella was at that time a backwater of Greek culture, and **15** his arrival announced a new era of what historians would later call "enlightened monarchy," **16** even though that term is used much more to describe monarchies in the eighteenth century.

12

A) NO CHANGE
B) disappeared from both
C) disappeared both
D) from both disappeared

13

A) NO CHANGE
B) ameliorated
C) gone down
D) subsided

14

A) NO CHANGE
B) in his own right,
C) in his own rite,
D) by his own rite,

15

A) NO CHANGE
B) Aristotle's
C) their
D) the

16

Which of the following true statements would best conclude the paragraph by emphasizing the change that Alexander's rule brought to Macedonia?

A) NO CHANGE
B) although those who suffered defeat at Alexander's hands might not have seen it that way.
C) suggesting a style for the reigns of both Julius Caesar and Napoleon Bonaparte.
D) underlining further that Philip's former militaristic state was entering a new age.

CONTINUE

Still, the age was not entirely new. Alexander spent nearly all his time abroad, first uniting the Greek kingdom that threatened to fall apart at Philip's death, then moving on to broader military conquests. **17** Alexander had conquered an incredible amount of land by the time of his death in 323 BCE, **18** as his empire stretched from Greece to modern-day India, some two million square miles. When his armies conquered Persia (now Iran and Iraq) once and for all, he took on the title by which he is still known today: King of Babylon, King of Asia, King of the Four Quarters of the World.

17

The author wants to insert an introductory phrase or clause at the beginning of this sentence that will emphasize the continuity Alexander's reign had with the previous one. Which of the following choices would most effectively give this emphasis?

A) In what must have been truly exhausting,

B) With great ambition,

C) As his father had before him,

D) Just as historians have noted,

18

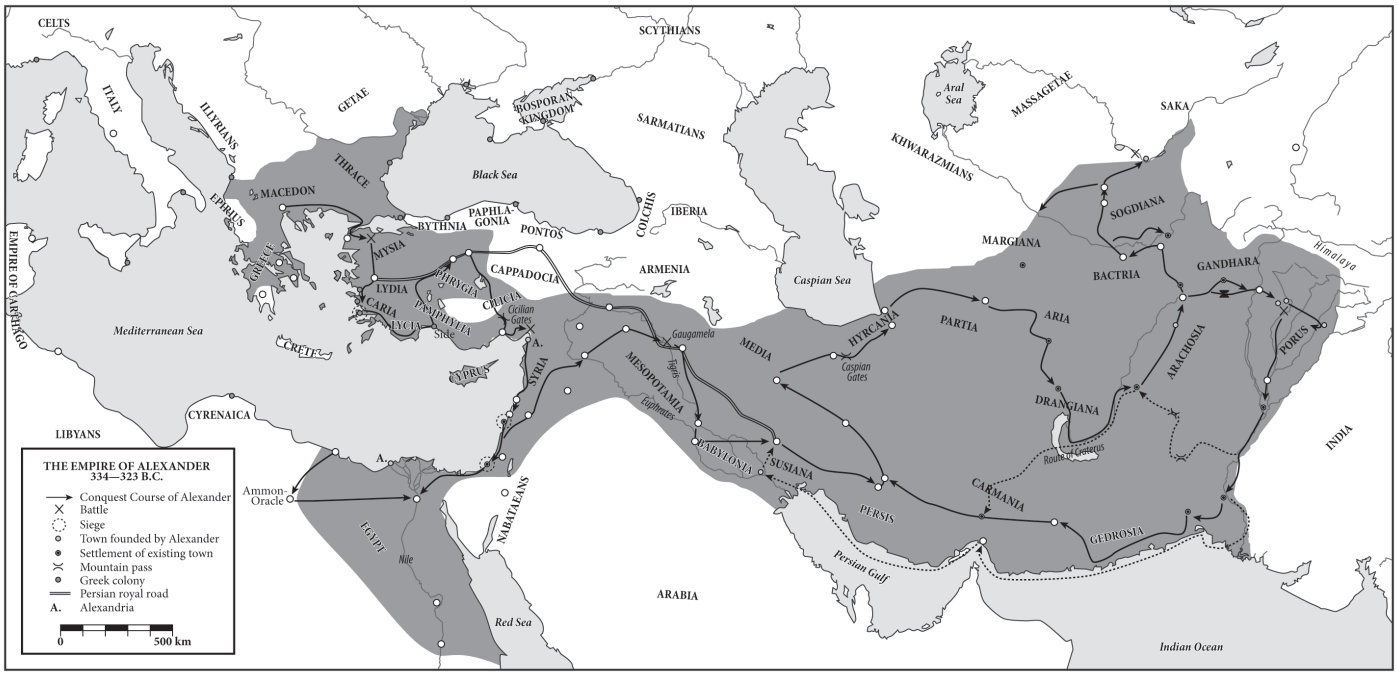

Which of the following choices gives information consistent with the map shown below?

A) NO CHANGE

B) while he traveled on foot throughout most of modern-day Europe,

C) because he circled the entire Mediterranean Sea and much of the Indian Ocean,

D) as he conquered all of Italy hundreds of years before Caesar had done so,

Extent of the empire of Alexander the Great

CONTINUE

Alexander's historical importance is not merely one of military might, however. **19** He moved to these different parts of the world, he brought Greek culture with him. His reign marks **20** an unprecedented instance of contact between the ancient East and West. Over twenty cities throughout the empire bear his name. Alexandria, Egypt, perhaps the most famous of these cities, continues to **21** thrive. It is the second-largest city in the modern nation of Egypt.

Perhaps history is the wrong place to understand the accomplishments of Alexander the Great. Epic poetry seems more suitable. After all, Alexander's great teacher Aristotle showed him Homer's *Iliad* and *Odyssey*, and it seems that Alexander himself understood his life as a shuttling back and forth between man and god, the individual and the world, and the natural **22** and the unnatural.

19

A) NO CHANGE
B) As he
C) Although he
D) Moreover, he

20

Which of the following alternatives to the underlined portion would NOT be acceptable?

A) an unparalleled
B) a pioneering
C) an ahistorical
D) a never before seen

21

Which of the following is the most effective way to combine these two sentences?

A) thrive; it is
B) thrive, is
C) thrive. It's
D) thrive and is

22

A) NO CHANGE
B) versus
C) from
D) but

CONTINUE

Questions 23–33 are based on the following passage.

Brother, Can You Spare a Dime?

Although printed cheaply and for quick consumption, **23** today's experience of culture is largely shaped by dime novels. For much of the nineteenth century, Americans consumed fiction, poetry, and non-fiction by way of literary periodicals. Some of our best-known authors from this period, **24** though there were also some notable exceptions, published something close to their complete works between the pages of countless periodicals.

23

A) NO CHANGE

B) we experience culture the way we do because of dime novels.

C) dime novels have shaped the way we experience culture today.

D) the shape of dime novels influences of cultural experiences.

24

Which of the following true phrases gives the most specific information in the context?

A) NO CHANGE

B) some of the best-known authors of all time,

C) and some who were not so well-known,

D) especially Edgar Allan Poe and Nathaniel Hawthorne,

CONTINUE

Things started to change around the Civil War. Harriet Beecher Stowe's great **25** novel, *Uncle Tom's Cabin* had been an enormously popular serial novel in the abolitionist periodical *The National Era*. By the time the novel's forty-week run had concluded, however, publishers were clamoring for an actual book. **26** That book went on to become the first American bestseller. And it showed that Americans were willing to pay for books, which had, to that point, been too expensive to print and subsequently to buy. **27**

25

A) NO CHANGE

B) novel, *Uncle Tom's Cabin,*

C) novel *Uncle Tom's Cabin*,

D) novel *Uncle Tom's Cabin*

26

If the author were to remove the phrase "for an actual book" (ending the sentence at the word *clamoring*), the sentence would lose

A) specific information that clarifies the subject of the next sentence.

B) a description of the greed of publishers in the nineteenth century.

C) details that show how Stowe's work came to be so popular.

D) nothing, because this information is implied in the word "clamoring."

27

At this point, the writer is considering adding the following true statement:

> The average annual income for men in New England from 1820–1850 was a mere $323.25.

Should the writer make this addition here?

A) Yes, because it makes clear how expensive books must have been in the period.

B) Yes, because it shows that even those in New England could not afford books printed there.

C) No, because it strays from the paragraph's focus on the changes in book publishing.

D) No, because it suggests that people in New England were not wealthy enough to read.

CONTINUE

In 1860, Irwin and Erastus Beadle published the first in a long series of what **28** would become known as Beadle's Dime Novels. The first was called *Malaeska, The Indian Wife of the White Hunter*. By the turn of the nineteenth century, dime novels were everywhere.

The **29** affects are difficult to chart, but we can actually see the influence of these dime novels everywhere. Much of the mythology of the Old West, for example, was concretized in these dime novels, and William Bonney and James Butler Hickok became the folk heroes Billy the Kid and Wild Bill Hickok as the dime novels charted their (largely imagined) adventures. **30**

28

A) NO CHANGE
B) becomes
C) is
D) would have become

29

A) NO CHANGE
B) effects
C) effect's
D) affect's

30

The author is considering deleting the names "Billy the Kid and Wild Bill Hickok" from the preceding sentence. Should the names be kept or deleted?

A) Kept, because they are specific names in a sentence that speaks in generalities.
B) Kept, because they demonstrate the transformation described in the sentence.
C) Deleted, because they are nicknames of people whose true names are already listed in the sentence.
D) Deleted, because they encourage the frontier behavior that made the Wild West such a violent place.

CONTINUE

The new media of the twentieth-century—film, radio, and comic books—may have replaced the dime novel, but they did so with much they had **31** been taught from the dime novel's popularity. All three media, for instance, borrowed characters that had become popular in dime novels—characters such as Frank Reade and Nick Carter, Master Detective. Then, in comic books and radio, a new generation of superheroes—The Shadow, Superman, and Popeye—was created in the mold of the old swashbuckling romanciers of the dime-novel era.

So today, as we enjoy superhero action films or boy-wizard series of novels, we should be aware that there is nothing new under the sun. Indeed, **32** for our hopelessly mass-media universe, this now forgotten form laid the foundation, pushing the same books onto countless readers. Such a feat may be commonplace as films gross many billions of dollars at the box office, but in the nineteenth century, the dime novel brought a new **33** frame of reference and a belief that the small world was getting larger bit by bit.

31

A) NO CHANGE
B) got
C) learned
D) brought

32

If the punctuation is adjusted accordingly, the best placement for the underlined portion would be

A) where it is now.
B) after the word *form*.
C) after the word *foundation*.
D) at the end of the sentence.

33

Which of the following alternatives to the underlined portion would NOT be acceptable?

A) paradigm
B) integration
C) framework
D) context

CONTINUE

Questions 34–44 are based on the following passage and supplementary material.

The Tiger Moth's Phantom Target

— 1 —

Bats have always seemed mysterious predators. While many other animal predators use methods **34** similar to human hunters, bats have evolved a series of unique methods of capturing prey. **35** The main curiosity among the bat's weaponry is its use of echolocation, or sonar.

— 2 —

Because bats hunt in the dark, they are not often able to see their prey. Instead, they use a process wherein they emit sounds and listen for the echoes. If **36** they are, say, standing atop a mountain and shout, you can figure out the distance across the canyon using the speed of sound waves and a series of precise calculations. Using its innate senses, a bat does these same **37** calculations instinctively. With extreme precision, a bat can identify its prey's location and size in the dark and capture its prey. While a bat does have relatively acute vision, **38** though not nearly as acute as some species of shrimp, its echolocation is what makes it such an effective predator.

34

A) NO CHANGE
B) similar to that of human hunters,
C) similar to those of human hunters,
D) like human hunters,

35

A) NO CHANGE
B) The echolocation, sonar, of the bat's weaponry is its main curiosity.
C) The bat has a curious weaponry, main among which is its echolocation and sonar.
D) The bat's weaponry is mainly curious in its use of echolocation of sonar.

36

A) NO CHANGE
B) they're,
C) one is,
D) you are,

37

A) NO CHANGE
B) calculations by instinct.
C) calculations with its instincts.
D) calculations.

38

The writer intends to insert a phrase or clause that emphasizes a common misunderstanding about bats' vision. Which of the following would best suit that intention?

A) NO CHANGE
B) undermining the cliché "blind as a bat,"
C) despite the pitch darkness in which it hunts,
D) in addition to its incredible hearing,

CONTINUE

— 3 —

However, scientists have recently discovered a species that can disrupt the bat's usually failsafe echolocation. The tiger moth, a victim of bat predation for over 50 million years, has figured out a way to "jam" **39** its system of echolocation. Most tiger moths can emit clicks that warn bats away from the moths, suggesting that the moths might be inedible toxic compounds. **40**

— 4 —

In the long history of bat research, scientists have never seen the like of these tiger moths. Although human methods of warfare have used sonic deception for as long as such warfare has existed, the tiger moth and **41** their sonar jamming provide one of the first instances of aural camouflage in the animal kingdom that scientists have discovered. It seems that no matter how ancient the conflict, bats and tiger moths continue to attack, **42** counterattack, and adapt in a war as old as time.

39

A) NO CHANGE
B) the bats'
C) the bat's
D) the bats

40

If the writer were to delete the words *inedible* and *toxic* from the preceding sentence, the sentence would primarily lose

A) an indication that the tiger moth is not consumed by any predators.
B) a specific description of the compound that prevents the bat from eating the tiger moth.
C) a detailed analysis of the mechanism of the clicks that produce this particular compound.
D) nothing, because the information is stated elsewhere in the passage.

41

A) NO CHANGE
B) it's
C) its
D) its'

42

A) NO CHANGE
B) counterattack, and, adapt
C) counterattack and adapt
D) counterattack and adapt,

CONTINUE

— 5 —

One species, the tiger moth *Bertholdia trigona*, has done even better. This species emits a high-frequency clicking noise that throws off the bat's sonar altogether. While no one is certain exactly how these clicks camouflage the *B. trigona*, the clicks have been remarkably successful in defending the moths from bat attacks. Some suggest that the clicks force bats to misinterpret their sensory data, taking the moth clicks for their own echoes. As a result, bats **43** miss their prey at the moment of attempted capture, and the tiger moths flit away unharmed. **44**

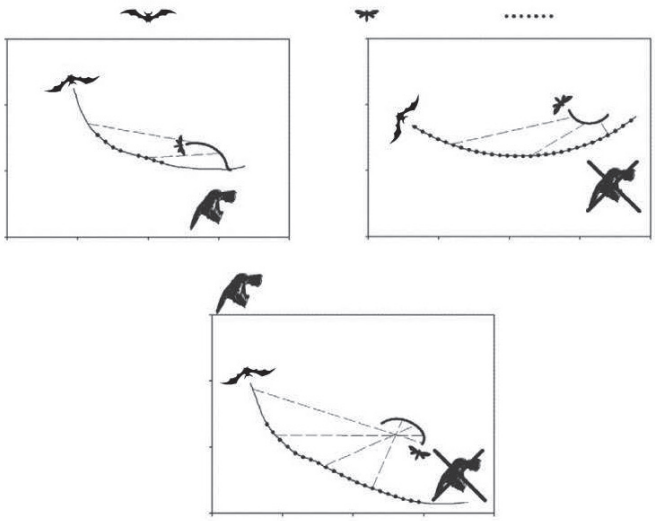

This image is adapted from the *Journal of Experimental Biology* © 2011.

43

Which of the following provides accurate information based on the diagrams?

A) NO CHANGE

B) attack other animals they find easier to detect,

C) fly after one another, bonking their heads together,

D) hear no sounds at all,

44

In the context of the passage as a whole, the best placement for paragraph 5 would be

A) where it is now.

B) after paragraph 1.

C) after paragraph 2.

D) after paragraph 3.

STOP

If you finish before time is called, you may check your work on this section only.
Do not turn to any other section in the test.

Math Test – No Calculator

25 MINUTES, 20 QUESTIONS

Turn to Section 3 of your answer sheet to answer the questions in this section.

DIRECTIONS

For questions 1–15, solve each problem, choose the best answer from the choices provided, and fill in the corresponding circle on your answer sheet. **For questions 16–20**, solve the problem and enter your answer in the grid on the answer sheet. Please refer to the directions before question 16 on how to enter your answers in the grid. You may use any available space in your test booklet for scratch work.

NOTES

1. The use of a calculator **is not permitted**.
2. All variables and expressions used represent real numbers unless otherwise indicated.
3. Figures provided in this test are drawn to scale unless otherwise indicated.
4. All figures lie in a plane unless otherwise indicated.
5. Unless otherwise indicated, the domain of a given function f is the set of all real numbers x for which $f(x)$ is a real number.

REFERENCE

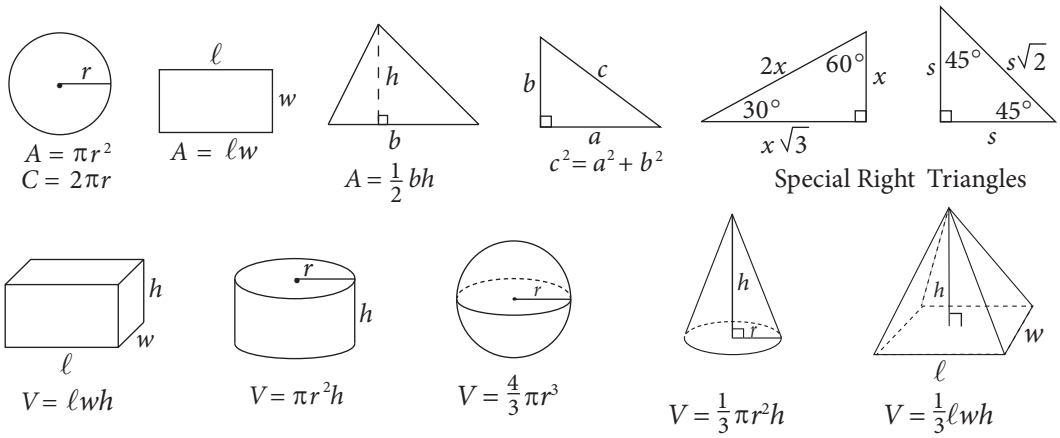

The number of degrees of arc in a circle is 360.
The number of radians of arc in a circle is 2π.
The sum of the measures in degrees of the angles of a triangle is 180.

CONTINUE

1

Which of the following equations has a vertex of (3, –3) ?

A) $y = 5(x - 3)^2 - 3$

B) $y = 5(x + 3)^2 - 3$

C) $y = 5(x - 3)^2 + 3$

D) $y = 5(x + 3)^2 + 3$

2

A beverage store charges a base price of x dollars for one keg of root beer. A sales tax of a certain percentage is applied to the base price, and an untaxed deposit for the keg is added. If the total amount, in dollars, paid at the time of purchase for one keg is given by the expression $1.07x + 17$, then what is the sales tax, expressed as a percentage of the base price?

A) 0.07%

B) 1.07%

C) 7%

D) 17%

3

Syed took out a cash advance of d dollars from a financing company. The company deducts a fee of $\frac{1}{3}$ of the original advanced amount along with a wire transfer fee of $30.00. Which of the following represents the final advanced amount that Syed receives after all applied fees, in dollars?

A) $\frac{1}{3}d - 30$

B) $\frac{1}{3}(d - 30)$

C) $\frac{2}{3}(d - 30)$

D) $\frac{2}{3}d - 30$

4

What is the equation of a line that contains the point (1, 6) and has a y-intercept of 4 ?

A) $y = \frac{1}{2}x + 4$

B) $y = x + 4$

C) $y = 2x + 4$

D) $y = 4x + 2$

CONTINUE

5

The number of bonus points, $B(p)$, that a credit card holder receives is given by the function $B(p) = 4p + 7$, where p represents the number of purchases made. If the number of purchases is increased by 3, by how much does the number of bonus points increase?

A) 3

B) 4

C) 12

D) 19

6

Jeff tests how the total volume occupied by a fluid contained in a graduated cylinder changes when round marbles of various sizes are added. He found that the total volume occupied by the fluid, V, in cubic centimeters, can be found using the equation below, where x equals the number of identical marbles Jeff added, one at a time, to the cylinder, and r is the radius of one of the marbles.

$$V = 24\pi + x\left(\frac{4}{3}\pi r^3\right)$$

If the volume of the graduated cylinder is 96π cubic centimeters, then, what is the maximum number of marbles with a radius of 3 centimeters that Jeff can add without the volume of the fluid exceeding that of the graduated cylinder?

A) 1

B) 2

C) 3

D) 4

7

If b is two more than one-third of c, which of the following expresses the value of c in terms of b ?

A) $c = \frac{b-2}{3}$

B) $c = \frac{b+2}{3}$

C) $c = 3(b - 2)$

D) $c = 3(b - 6)$

8

The rotation rate of a mixing blade, in rotations per second, slows as a liquid is being added to the mixer. The blade rotates at 1,000 rotations per second when the mixer is empty. The rate at which the blade slows is four rotations per second less than three times the square of the height of the liquid. If h is the height of liquid in the mixer, which of the following represents $R(h)$, the rate of rotation?

A) $4 - 9h^2$

B) $1{,}000 - (4 - 3h)$

C) $1{,}000 - (9h - 4)$

D) $1{,}000 - (3h^2 - 4)$

CONTINUE

9

A dental hygiene company is creating a new 24-ounce tube of toothpaste by combining its most popular toothpastes, Cavity Crusher and Bad Breath Obliterator. Cavity Crusher contains 0.25% of sodium fluoride as its active ingredient, and Bad Breath Obliterator contains 0.30% of triclosan as its active ingredient for a total of 0.069 ounces of active ingredients in both toothpastes. Solving which of the following systems of equations yields the number of ounces of Cavity Crusher, c, and the number of ounces of Bad Breath Obliterator, b, that are in the new toothpaste?

A) $c + b = 0.069$
$0.25c + 0.3b = 24$

B) $c + b = 24$
$0.0025c + 0.003b = 0.069$

C) $c + b = 24$
$0.025c + 0.03b = 0.069$

D) $c + b = 24$
$0.25c + 0.3b = 0.069$

10

$$\frac{2d^2 - d - 10}{d^2 + 7d + 10} = \frac{d^2 - 4d + 3}{d^2 + 2d - 15}$$

In the equation above, what is the value of d?

A) -4

B) 2

C) 4

D) 6

11

Which of the following is a possible equation for a circle that is tangent to both the x-axis and the line $x = 4$?

A) $(x + 2)^2 + (y + 2)^2 = 4$

B) $(x + 2)^2 + (y - 2)^2 = 4$

C) $(x - 2)^2 + (y + 4)^2 = 4$

D) $(x - 6)^2 + (y - 2)^2 = 4$

CONTINUE

12

Reactant A is placed in a beaker, to which Reactant B will be added. Reactants A and B will not react unless B gets to a certain concentration. Once the reaction starts, both concentrations decrease until B has been consumed. Which of the following graphs, showing concentration in moles as a function of time in seconds, represents the reaction?

A)

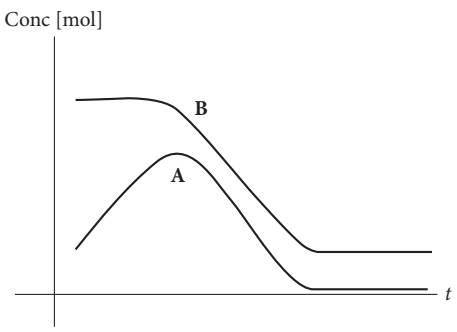

B)

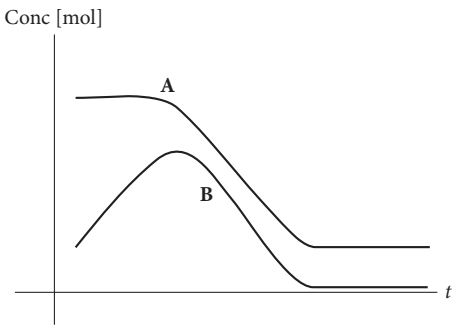

C)

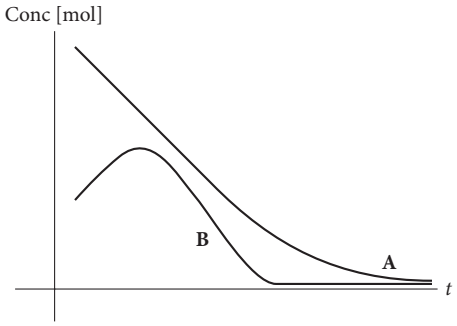

D)

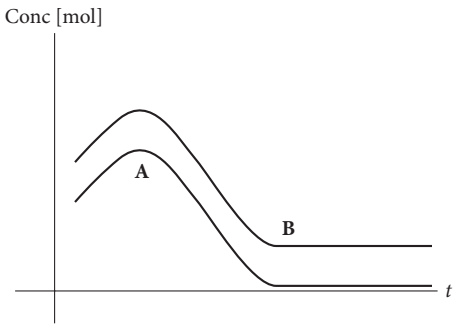

13

$$-2y \le 8$$
$$y - 3 \le x$$
$$-\frac{1}{3}y + 1 \ge x$$

Which of the following graphs shows the solution to the system of inequalities above?

A)

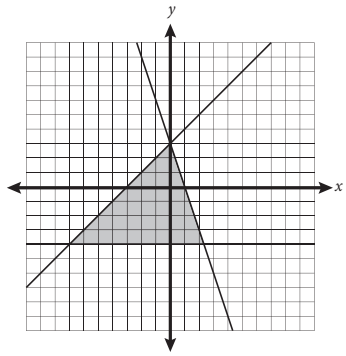

B)

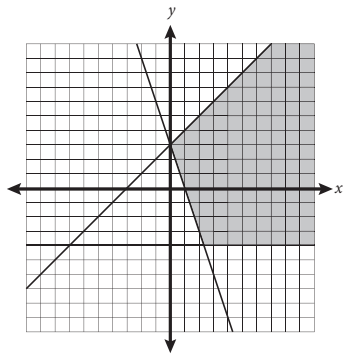

C)

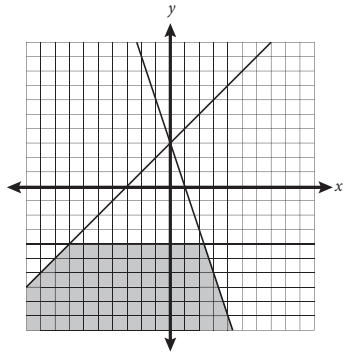

D)

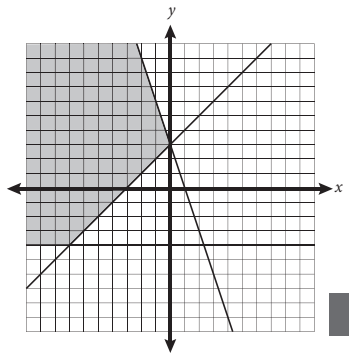

CONTINUE

14

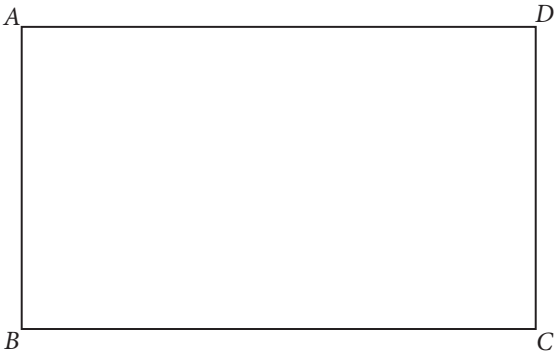

If rectangle $ABCD$ has an area of 48 and the tangent of $\angle BCA$ (not shown) is $\frac{3}{4}$, then which of the following is the length of $\overline{BD}$ (not shown)?

A) 5

B) 10

C) 13

D) It cannot be determined from the given information.

15

Which of the following is equivalent to

$$\frac{2m+6}{4} \times \frac{6m-36}{3m+9}\ ?$$

A) $\dfrac{12m^2 - 216}{12m + 36}$

B) $\dfrac{8m - 30}{3m + 13}$

C) $\dfrac{m - 6}{4}$

D) $m - 6$

CONTINUE

DIRECTIONS

For questions 16–20, solve the problem and enter your answer in the grid, as described below, on the answer sheet.

1. Although not required, it is suggested that you write your answer in the boxes at the top of the columns to help you fill in the circles accurately. You will receive credit only if the circles are filled in correctly.
2. Mark no more than one circle in any column.
3. No question has a negative answer.
4. Some problems may have more than one correct answer. In such cases, grid only one answer.
5. **Mixed numbers** such as $3\frac{1}{2}$ must be gridded as 3.5 or 7/2. (If 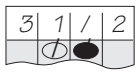 is entered into the grid, it will be interpreted as $\frac{31}{2}$, not as $3\frac{1}{2}$.)
6. **Decimal Answers:** If you obtain a decimal answer with more digits than the grid can accommodate, it may be either rounded or truncated, but it must fill the entire grid.

Answer: $\frac{7}{12}$

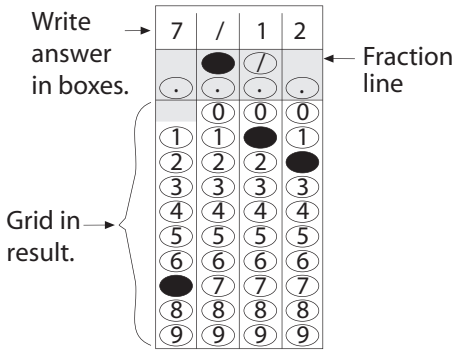

Answer: 2.5

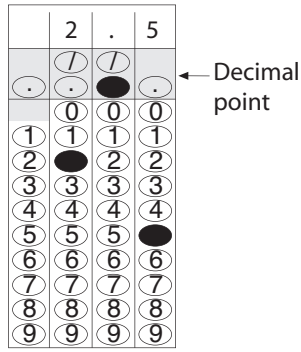

Acceptable ways to grid $\frac{2}{3}$ are:

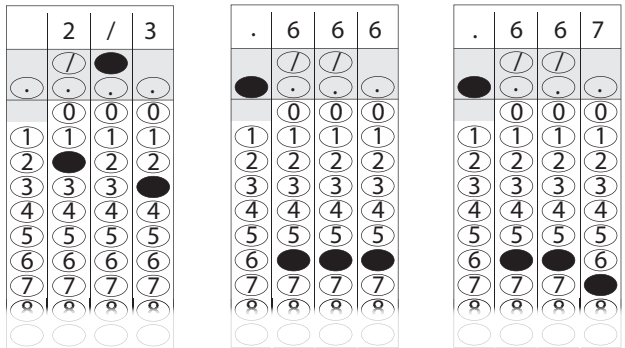

Answer: 201 – either position is correct

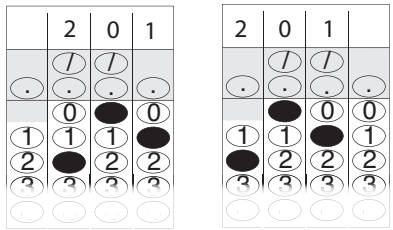

NOTE: You may start your answers in any column, space permitting. Columns you don't need to use should be left blank.

CONTINUE

16

A rectangular box has sides 3, 4, and x and a volume of 18. What is the value of x ?

17

Jeanne babysits Chuy one day each week. Jeanne charges a $20 fee for the day, plus $5.50 for every 30 minutes of babysitting. How much has Jeanne earned after three hours of babysitting? (Disregard the $ sign when gridding your answer.)

18

The parabola $y = -x^2 + 5x + 6$ is intersected by the line $y = -\frac{1}{2}x + 12$. What is the y-coordinate of the intersection closest to the x-axis?

CONTINUE

19

$$13r + 8v = 47$$
$$22v = 63 - 17r$$

Based on the system of equations above, what is the sum of r and v ?

20

A gardener has a cultivated plot that measures 4 feet by 6 feet. Next year, she wants to double the area of her plot by increasing the length and width by x feet. What is the value of x ?

STOP

If you finish before time is called, you may check your work on this section only. Do not turn to any other section in the test.

Math Test – Calculator

55 MINUTES, 38 QUESTIONS

Turn to Section 4 of your answer sheet to answer the questions in this section.

DIRECTIONS

For questions 1–30, solve each problem, choose the best answer from the choices provided, and fill in the corresponding circle on your answer sheet. **For questions 31–38**, solve the problem and enter your answer in the grid on the answer sheet. Please refer to the directions before question 31 on how to enter your answers in the grid. You may use any available space in your test booklet for scratch work.

NOTES

1. The use of a calculator **is permitted**.
2. All variables and expressions used represent real numbers unless otherwise indicated.
3. Figures provided in this test are drawn to scale unless otherwise indicated.
4. All figures lie in a plane unless otherwise indicated.
5. Unless otherwise indicated, the domain of a given function f is the set of all real numbers x for which $f(x)$ is a real number.

REFERENCE

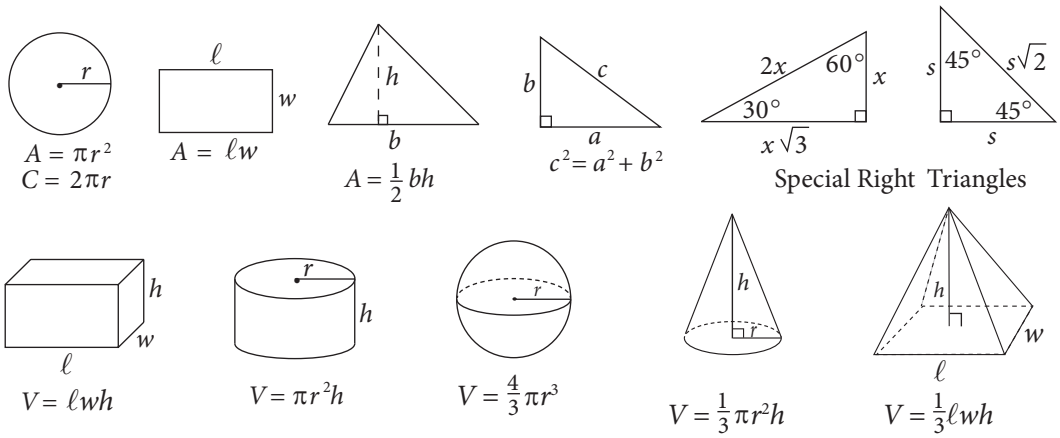

The number of degrees of arc in a circle is 360.
The number of radians of arc in a circle is 2π.
The sum of the measures in degrees of the angles of a triangle is 180.

CONTINUE

1

The population, P, of Town Y since 1995 can be estimated by the equation $P = 1.0635x + 3{,}250$, where x is the number of years since 1995 and $0 \le x \le 20$. In the context of this equation, what does the number 1.0635 most likely represent?

A) The estimated population of town Y in 1995

B) The estimated population of town Y in 2015

C) The factor by which the population of town Y increased yearly

D) The factor by which the population of town Y decreased yearly

2

If $x^2 + 12x = 64$ and $x > 0$, what is the value of x ?

A) 2

B) 4

C) 8

D) 16

3

Sai is ordering new shelving units for his store. Each unit is 7 feet in length and extends from floor to ceiling. The total length of the walls in Sai's store is 119 feet, which includes a length of 21 feet of windows along the walls. If the shelving units cannot be placed in front of the windows, which of the following inequalities includes all possible values of r, the number of shelving units that Sai could use?

A) $r \le \frac{119-21}{7}$

B) $r \ge \frac{119+21}{7}$

C) $r \le 119 - 21 + 7r$

D) $r \ge 119 + 21 - 7r$

CONTINUE

4

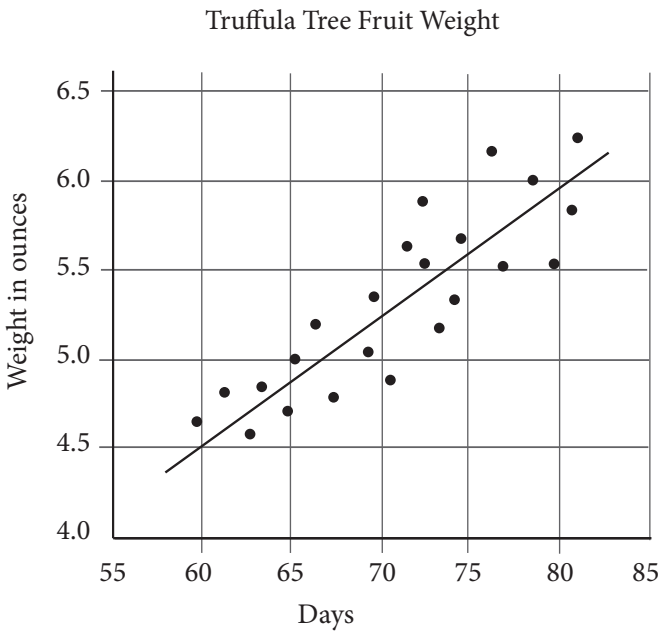

The scatterplot above shows the weight, in ounces, of the fruits on a certain truffula tree from days 55 to 85 after flowering. According to the line of best fit in the scatterplot above, which of the following is the closest approximation of the number of days after flowering of a truffula fruit that weighs 5.75 ounces?

A) 63

B) 65

C) 77

D) 81

5

Hannah placed an online order for shirts that cost \$24.50 per shirt. A tax of 7% is added to the cost of the shirts, before a flat, untaxed shipping rate of \$6 is charged. Which of the following represents Hannah's total cost for s shirts, in dollars?

A) $0.07(24.50s + 6)$

B) $1.07(24.50 + 6)s$

C) $1.07(24.50s) + 6$

D) $1.07(24.50 + s) + 6$

6

Once a certain plant begins to grow, its height increases at a linear rate. After six weeks, the plant is 54 centimeters tall. Which of the following functions best models the relationship between $h(w)$, the height, in centimeters, of the plant, and w, the number of weeks that the plant has been growing?

A) $h(w) = 6w$

B) $h(w) = 9w$

C) $h(w) = 54w$

D) $h(w) = 54 + w$

CONTINUE

7

Which of the following is equivalent to $(12x^2 + 4x + 5y) + (3x^2 - 2x + 3y)$?

A) $2x^2 - 2x + 8y$

B) $2x^2 + 15x + 8y$

C) $15x^2 - 2x + 8y$

D) $15x^2 + 2x + 8y$

8

An advertisement for Royal Rat Rations states: "7 out of 8 veterinarians recommend Royal Rat Rations for your fancy rat." No other information about the data is provided by the company.

Based on this data, which of the following inferences is most valid?

A) Royal Rat Rations provides the best nutrition for fancy rats.

B) If you do not feed your rat Royal Rat Rations, your rat will be unhealthy.

C) Only one veterinarian does not recommend Royal Rat Rations for your fancy rat.

D) Of the veterinarians surveyed by Royal Rat Rations, the majority recommend Royal Rat Rations for your fancy rat.

9

$$\frac{1}{2}t + 4 = \frac{3}{4}t - 5$$

In the equation above, what is the value of t ?

A) 4

B) 9

C) 18

D) 36

10

Dogs need 8.5 to 17 ounces of water each day for every 10 pounds of their weight. Everett has two dogs—Ringo is a 35-pound black lab mix, and Elvis is a 55-pound beagle. Which of the following ranges represents the approximate total number of ounces of water, w, that Elvis and Ringo need in a week?

A) $77 \le w \le 153$

B) $109 \le w \le 218$

C) $536 \le w \le 1{,}071$

D) $765 \le w \le 1{,}530$

CONTINUE

11

Priya is planning to send her favorite dry rub recipe to a friend who lives in France. Before sending the recipe, Priya wants to convert the American customary units in the instructions into metric units so that her friend will easily be able to understand the measurements. If the recipe calls for a ratio of four ounces of paprika to every seven ounces of chili powder, and if Priya's friend is planning to make a large batch of dry rub with 91 total ounces of chili powder, approximately how many total grams of paprika and chili powder will the recipe require? (1 ounce = 28.3 grams)

A) 4,047 grams

B) 4,521 grams

C) 4,925 grams

D) 5,149 grams

12

Luciano measured the amount of water that evaporated over a period of time from a container holding w ounces of water, where w is greater than 12. By the end of the first day, the cup had lost 2 ounces of water. By the end of the 7th day, the cup had lost an additional 8 ounces of water. By the end of the 11th day, the cup had lost half of the water that remained after the 7th day. Which of the following represents the remaining amount of water, in ounces, in Luciano's container at the end of the 11th day?

A) $\frac{w-2}{8}$

B) $\frac{w-2}{2} - 10$

C) $\frac{1}{2}w - 10$

D) $\frac{w-10}{2}$

CONTINUE

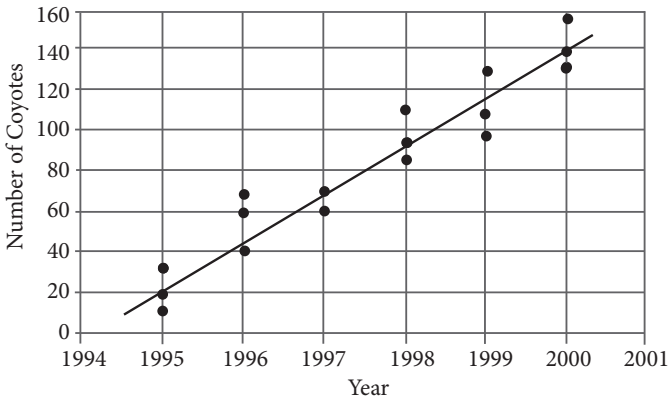

Questions 13 and 14 refer to the following information.

In the 1990s, the park rangers at Yellowstone National Park implemented a program aimed at increasing the dwindling coyote population in Montana. Results of studies of the coyote population in the park are shown in the scatterplot below.

Coyote Population in Yellowstone Park

13

Based on the line of best fit in the scatterplot above, which of the following is the closest to the average annual increase in coyotes in Yellowstone Park between 1995 and 2000 ?

A) 22

B) 24

C) 26

D) 28

14

According to the data in the scatterplot, which of the following best represents the percent increase between the median of the results of the studies from 1995 and the median of the results of the studies from 1996 ?

A) 50%

B) 100%

C) 150%

D) 200%

CONTINUE

15

Bailey's Boutique Clothing is having a 20% off sale during which shirts cost \$30.00 and pants cost \$60.00. On the day of the sale, Bailey's sells a total of 60 shirts and pants and earned a total of \$2,250. On a regular day, Bailey's sells $\frac{2}{3}$ the number of shirts and pants sold during the sale and earns a total of \$1,875. Solving which of the following systems of equations yields the number of shirts, s, and the number of pants, p, sold during a regular day?

A) $s + p = 40$
$37.5s + 75p = 1{,}875$

B) $s + p = 40$
$30s + 60p = 2{,}250$

C) $s + p = 60$
$30s + 60p = 2{,}250$

D) $s + p = 2{,}250$
$30s + 60p = 60$

16

Bryan, who works in a high-end jewelry store, earns a base pay of \$10.00 per hour plus a certain percent commission on the sales that he helps to broker in the store. Bryan worked an average of 35 hours per week over the past two weeks and helped to broker sales of \$5,000.00 worth of jewelry during that same two-week period. If Bryan's earnings for the two-week period were \$850.00, what percent commission on sales does Bryan earn?

A) 1%

B) 2%

C) 3%

D) 4%

17

If $\frac{(C+x)}{x-3} = \frac{x+8}{3}$, which of the following could be an expression of C in terms of x?

A) $3(1 + x)$

B) $x^2 + 2x - 24$

C) $\frac{1}{3}(x+6)(x-4)$

D) $\frac{1}{3}(x-3)(x+8)$

18

Lennon has 6 hours to spend in Ha Ha Tonka State Park. He plans to drive around the park at an average speed of 20 miles per hour, looking for a good trail to hike. Once he finds a trail he likes, he will spend the remainder of his time hiking it. He hopes to travel more than 60 miles total while in the park. If he hikes at an average speed of 1.5 miles per hour, which of the following systems of inequalities can be solved for the number of hours Lennon spends driving, d, and the number of hours he spends hiking, h, while he is at the park?

A) $1.5h + 20d > 60$
$h + d \leq 6$

B) $1.5h + 20d > 60$
$h + d \geq 6$

C) $1.5h + 20d < 60$
$h + d \geq 360$

D) $20h + 1.5d > 6$
$h + d \leq 60$

CONTINUE

19

In a certain sporting goods manufacturing company, a quality control expert tests a randomly selected group of 1,000 tennis balls in order to determine how many contain defects. If this quality control expert discovered that 13 of the randomly selected tennis balls were defective, which of the following inferences would be most supported?

A) 98.7% of the company's tennis balls are defective.

B) 98.7% of the company's tennis balls are not defective.

C) 9.87% of the company's tennis balls are defective.

D) 9.87% of the company's tennis balls are not defective.

20

If $-\frac{20}{7} < -3z + 6 < -\frac{11}{5}$, what is the greatest possible integer value of $9z - 18$?

A) 6

B) 7

C) 8

D) 9

21

$$-24 - 8j = 12k$$
$$3 + \frac{5}{3}k = -\frac{7}{6}j$$

Which of the following ordered pairs (j, k) is the solution to the system of equations above?

A) (6, –6)

B) (3, 0)

C) (0, 2)

D) (–4, 1)

CONTINUE

22

United States Investment in
Alternative Energy Sources

	Actual 2007 Investment	Projected 2017 Investment
Biofuels	0.31	0.34
Wind	0.40	0.32
Solar	0.27	0.30
Fuel Cells	0.02	0.04
Total	1.00	1.00

The table above shows the relative investment in alternative energy sources in the United States by type. One column shows the relative investment in 2007 of $75 million total invested in alternative energy. The other column shows the projected relative investment in 2017 given current trends. The total projected investment in alternative energy in 2017 is $254 million. Suppose that a new source of alternative energy, Cold Fusion, is perfected. It is projected that by 2017 that $57 million will be invested in Cold Fusion in the United States, without any corresponding reduction in investment for any other form of alternative energy. What portion of the total investment of alternative energy in the United States will be spent on biofuels?

A) 0.18

B) 0.22

C) 0.28

D) 0.34

23

$$(x - 2)^2 + y^2 = 36$$
$$y = -x + 2$$

The equations above represent a circle and a line that intersects the circle across its diameter. What is the point of intersection of the two equations that lies in Quadrant II ?

A) $\left(-3\sqrt{2}, 3\sqrt{2}\right)$

B) $(-4, 2)$

C) $\left(2+\sqrt{3}, 2\right)$

D) $\left(2-3\sqrt{2}, 3\sqrt{2}\right)$

CONTINUE

24

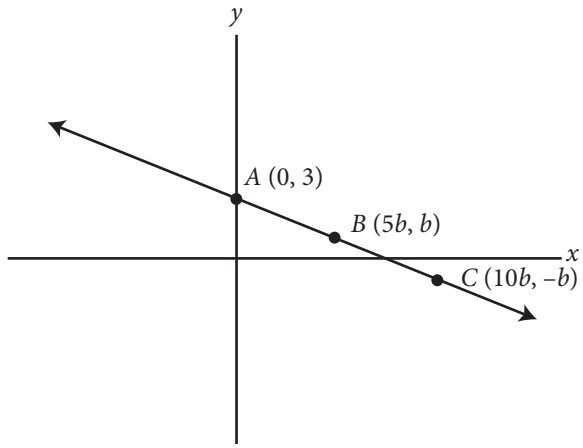

The graph of $f(x)$ is shown above in the xy-plane. The points (0, 3), ($5b$, b), and ($10b$, $-b$) are on the line described by $f(x)$. If b is a positive constant, what are the coordinates of point C ?

A) (5, 1)

B) (10, –1)

C) (15, –0.5)

D) (20, –2)

25

Melanie puts $1,100 in an investment account that she expects will make 5% interest for each three-month period. However, after a year she realizes she was wrong about the interest rate and she has $50 less than she expected. Assuming the interest rate the account earns is constant, which of the following equations expresses the total amount of money, x, she will have after t years using the actual rate?

A) $x = 1{,}100(1.04)^{4t}$

B) $x = 1{,}100(1.05)^{4t-50}$

C) $x = 1{,}100(1.04)^{t/3}$

D) $x = 1{,}100(1.035)^{4t}$

26

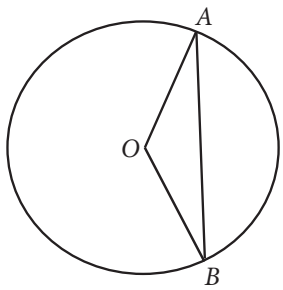

If the radius of the circle above is x, $\angle AOB = 120°$, and O is the center of the circle, what is the length of chord AB, in terms of x ?

A) $\sqrt{2}x$

B) $\sqrt{3}x$

C) $\dfrac{x}{\sqrt{2}}$

D) $\dfrac{x}{\sqrt{3}}$

CONTINUE

27

Students in a physics class are studying how the angle at which a projectile is launched on level ground affects the projectile's hang time and horizontal range. Hang time can be calculated using the formula $t = \frac{2v \cdot \sin(\theta)}{g}$, where t is the hang time in seconds, v is the initial launch velocity, θ is the projectile angle with respect to level ground, and g is the acceleration due to gravity, defined as 9.8 m/s^2. Horizontal range can be calculated using the formula $R = \frac{v^2 \sin(2\theta)}{g}$, where R is the distance the projectile travels from the launch site, in feet. Which of the following gives the value of v, in terms of R, t, and θ?

A) $v = \frac{t \sin(\theta)}{2R \sin(\theta)}$

B) $v = \frac{2t \sin(\theta)}{R \sin(\theta)}$

C) $v = \frac{2R \sin(\theta)}{t \sin(2\theta)}$

D) $v = \frac{2R \sin(2\theta)}{t \sin(\theta)}$

28

If $(i^{413})(i^x) = 1$, then what is one possible value of x?

A) 0

B) 1

C) 2

D) 3

CONTINUE

29

The function g is defined by $g(x) = 2x^2 - dx - 6$, where d is a constant. If one of the zeros of g is 6, what is the value of the other zero of g?

A) 2

B) $\frac{1}{2}$

C) $-\frac{1}{2}$

D) -2

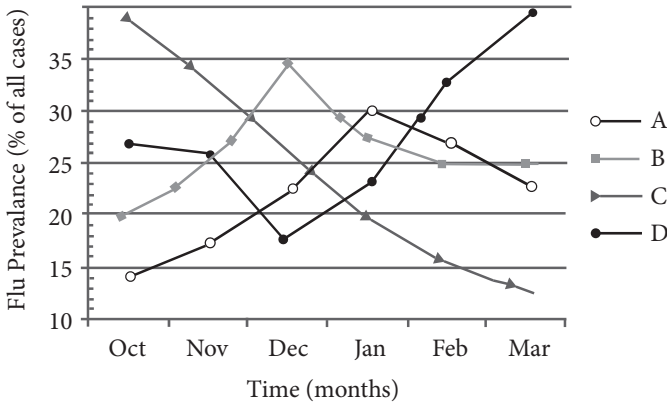

30

The flu shot for a flu season is created from four strains of the flu virus, named Strain A, B, C, and D, respectively. Medical researchers use the following data to determine the effectiveness of the vaccine over the flu season. Table 1 shows the effectiveness of the vaccine against each of these strains individually. The graph below the table shows the prevalence of each of these strains during each month of the flu season, represented as a percentage of the overall cases of flu that month.

Table 1

Strain	Effectiveness
A	35%
B	13%
C	76%
D	68%

For the strain against which the flu shot was the most effective, approximately how effective was the shot overall during the month that strain was least prevalent?

A) 13%

B) 20%

C) 27%

D) 48%

CONTINUE

DIRECTIONS

For questions 31–38, solve the problem and enter your answer in the grid, as described below, on the answer sheet.

1. Although not required, it is suggested that you write your answer in the boxes at the top of the columns to help you fill in the circles accurately. You will receive credit only if the circles are filled in correctly.
2. Mark no more than one circle in any column.
3. No question has a negative answer.
4. Some problems may have more than one correct answer. In such cases, grid only one answer.
5. **Mixed numbers** such as $3\frac{1}{2}$ must be gridded as 3.5 or 7/2. (If 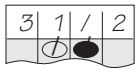 is entered into the grid, it will be interpreted as $\frac{31}{2}$, not as $3\frac{1}{2}$.)
6. **Decimal Answers:** If you obtain a decimal answer with more digits than the grid can accommodate, it may be either rounded or truncated, but it must fill the entire grid.

Answer: $\frac{7}{12}$

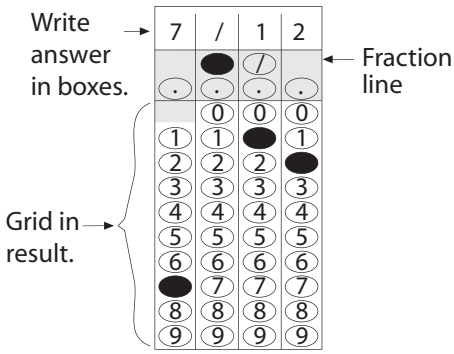

Answer: 2.5

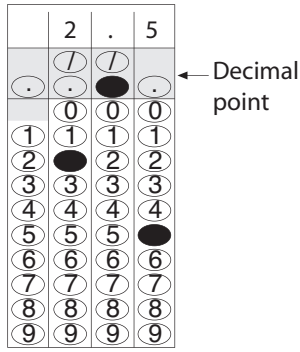

Acceptable ways to grid $\frac{2}{3}$ are:

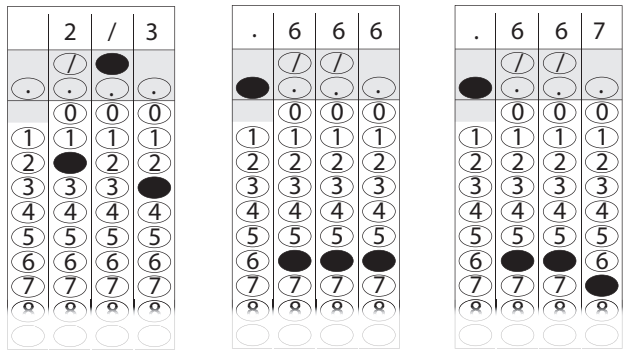

Answer: 201 – either position is correct

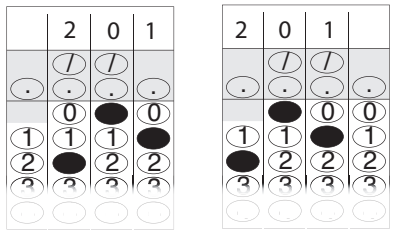

NOTE: You may start your answers in any column, space permitting. Columns you don't need to use should be left blank.

CONTINUE

31

If $9 > 3v - 3$, what is the greatest possible integer value of v ?

32

In the expression $\dfrac{\frac{6}{5}}{\frac{12}{2y} - \frac{5}{y}} = 1$, what is the value of y ?

33

During a presidential election, a high school held its own mock election. Students had the option to vote for Candidate A, Candidate B, or several other candidates. They could also choose to spoil their ballot. The table below displays a summary of the election results.

	Candidate A	Candidate B	Other	Total
10th grade	0.32	0.58	0.10	1.00
11th grade	0.50	0.42	0.08	1.00
12th grade	0.63	0.32	0.05	1.00
Total	0.48	0.44	0.08	1.00

614 students voted for Candidate A. Approximately how many students attend the school?

34

If $\tan\theta = \dfrac{12}{5}$, then $\cos\theta =$

CONTINUE

35

Marcellus is traveling abroad in Ghana and using traveler's checks, which he has acquired from Easy Traveler's Savings Bank. Easy Traveler's Savings Bank charges a 7% fee on traveler's checks, which can then be used like cash at any location overseas at the same exchange rate, and any change will then be returned to Marcellus in local currency. For this trip, Marcellus bought a 651 Cedi traveler's check and paid a fee of 32.30 USD (United States dollars) for the check.

While in Ghana, Marcellus finds Leon's Pawnshop and Barter, which offers store credit for Marcellus's briefcase equal to its value in Cedis. If Marcellus's briefcase is worth 5,000 USD at the same exchange rate at which he bought his traveler's check, then how much store credit, to the closest Cedi, will Marcellus receive for the briefcase?

36

A square is inscribed in a circle. The area of the square is what percent of the area of the circle? (Disregard the percent symbol when gridding your answer.)

CONTINUE

Questions 37 and 38 refer to the following information.

Professor Malingowski, a chemist and teacher at a community college, is organizing his graduated cylinders in the hopes of keeping his office tidy and setting a good example for his students. He has beakers with diameters, in inches, of $\frac{1}{2}$, $\frac{3}{4}$, $\frac{4}{5}$, 1, and $\frac{5}{4}$.

37

Professor Malingowski notices one additional cylinder lying on the ground, and can recall certain facts about it, but not its actual diameter. If he knows that the value of the additional graduated cylinder's diameter, x, will not create any modes and will make the mean of the set equal to $\frac{5}{6}$, what is the value of the additional cylinder's diameter?

38

With his original five cylinders, Professor Malingowski realizes that he is missing a cylinder necessary for his upcoming lab demonstration for Thursday's class. He remembers that the cylinder he needs, when added to the original five, will create a median diameter value of $\frac{9}{10}$ for the set of six total cylinders. He also knows that the measure of the sixth cylinder will exceed the value of the range of the current five cylinders by a width of anywhere from $\frac{1}{4}$ inches to $\frac{1}{2}$ inches, inclusive. Based on the above data, what is one possible value of y, the diameter of this missing sixth cylinder?

STOP

If you finish before time is called, you may check your work on this section only. Do not turn to any other section in the test.

SAT Essay

ESSAY BOOK

DIRECTIONS

The essay gives you an opportunity to show how effectively you can read and comprehend a passage and write an essay analyzing the passage. In your essay you should demonstrate that you have read the passage carefully, present a clear and logical analysis, and use language precisely.

Your essay must be written on the lines provided in your answer sheet booklet; except for the planning page of the answer booklet, you will receive no other paper on which to write. You will have enough space if you write on every line, avoid wide margins, and keep your handwriting to a reasonable size. Remember that people who are not familiar with your handwriting will read what you write. Try to write in print so that what you are writing is legible to those readers.

You have 50 minutes to read the passage and write an essay in response to the prompt provided inside this booklet.

REMINDER

— Do not write your essay in this booklet. Only what you write on the lined pages of your answer booklet will be evaluated.

— An off-topic essay will not be evaluated.

CONTINUE

As you read the passage below, consider how the author uses

- evidence, such as facts or examples, to support claims.
- reasoning to develop ideas and to connect claims and evidence.
- stylistic or persuasive elements, such as word choice or appeals to emotion, to add power to the ideas expressed.

Excerpted from "Making A Brain Map That We Can Use" by Alva Noë. Originally published January 16, 2015.

1 It is now conventional wisdom that the brain is the seat of the mind; it is alone through the brain's workings that we think and feel and know.

2 But what *is* a brain, anyway?

3 My thoughts turned to this question as I was reading a recent *New York Times* piece about Sebastian Seung's project to map the brain by tracing out each of the trillions of links between individual neurons. This undertaking to map the system of connections which make us what we are—to map what Seung called the connectome in his 2011 book—can seem, from a certain point of view, like a glorious and heroic step backward.

4 Trying to understand how the brain works by looking at the behavior of individual cells—so observed David Marr, one of modern cognitive science's foundational figures writing in the late 1970s—would be like trying to understand how a bird flies by examining the behavior of individual feathers. To understand flight, you need to understand aerodynamics; only once you get a handle on that can you ask how a structure of feathers, or any other physical system—such as a manufactured airship—can harness aerodynamics in the service of flight.

5 And so it is with the brain: Before we can understand how it works, it would seem that we need to understand what it's doing. But you can't read that off the action of individual cells. Just try!

6 Imagine you were to stumble one day upon a computer on the beach and imagine (very unrealistically) that you have never seen or heard of a computer before. How would you go about figuring out how it works? Well, one thing you could do would be to make a map of how all the detachable parts of the machine are connected. This piece of metal is soldered to this piece, which is stapled to this piece of plastic. And so on. Suppose you finished the job. Would you know what the thing is before you? Or how it works? Would your complicated, Rube-Goldberg-esque map of the connections between the parts even count as a model of the computer? Keep in mind that there are lots of different kinds of computers, made of lots of different materials, with lots of different types of parts and networks of connections. In fact, if Alan Turing was right (and Turing *was* right), the basic

CONTINUE

and essential job of a computer—the computing of computable functions—can be specified in entirely formal terms; the physical stuff of the computing machine is irrelevant to the question of what computations are being computed and, so, really, it is also irrelevant to the question of how this—or any other computer—works…

7 I'm raising both a practical point and a point of principle. The practical point is that we need some conception of what the whole *is for* before we have a ghost of a chance of figuring out how it works. This is Marr's point about feathers and flight. But there is also a matter of principle: When it comes to complex functional systems—like computers, for sure, and, probably, like brains—the laws and regularities and connections that matter are themselves *higher-level;* they don't bottom out in laws framed in terms of neuronal units any more than they do in laws framed in terms of quantum mechanical processes. The point is not just that it is hard to understand the brain's holistic operation in terms of what cells are doing but, instead, that it might be impossible—like trying to understand the stock market in terms of quantum mechanics. Surely, naturalism doesn't commit us to the view that it ought to be possible to frame a theory of the stock market in the terms of physics?

8 Gareth Cook, who wrote the recent *New York Times Magazine* article on Seung's quest, was wise to refer to Argentinian writer Jorge Luis Borges's cautionary tale, *On Exactitude In Science,* about a map being built as an exact, to-size replica of the domain being mapped. Such a map can't serve any explanatory purpose whatsoever. It won't be a useful map. My worry is that we already know that exactly the same thing is true of Seung's connectome.

Write an essay in which you explain how Noë builds an argument against the idea of cell-by-cell brain mapping. In your essay, analyze how Noë uses one or more of the features listed above (or features of your own choice) to strengthen the logic and persuasiveness of his argument. Be sure that your analysis focuses on the most relevant aspects of the passage.

Your essay should not explain whether you agree with Noë's claims, but rather explain how the author builds an argument to persuade his audience.

END OF TEST

DO NOT RETURN TO A PREVIOUS SECTION.

The Princeton Review®

Completely darken bubbles with a No. 2 pencil. If you make a mistake, be sure to erase mark completely. Erase all stray marks.

1.
YOUR NAME: (Print) _____ Last _____ First _____ M.I.

SIGNATURE: _____ DATE: ___ / ___ / ___

HOME ADDRESS: (Print) _____ Number and Street

_____ City _____ State _____ Zip Code

PHONE NO.: (Print) _____

IMPORTANT: Please fill in these boxes exactly as shown on the back cover of your test book.

2. TEST FORM

3. TEST CODE

4. REGISTRATION NUMBER

0	A	J	0	0	0	0	0	0	0	0
1	B	K	1	1	1	1	1	1	1	1
2	C	L	2	2	2	2	2	2	2	2
3	D	M	3	3	3	3	3	3	3	3
4	E	N	4	4	4	4	4	4	4	4
5	F	O	5	5	5	5	5	5	5	5
6	G	P	6	6	6	6	6	6	6	6
7	H	Q	7	7	7	7	7	7	7	7
8	I	R	8	8	8	8	8	8	8	8
9			9	9	9	9	9	9	9	9

5. YOUR NAME

First 4 letters of last name					FIRST INIT	MID INIT
A	A	A	A		A	A
B	B	B	B		B	B
C	C	C	C		C	C
D	D	D	D		D	D
E	E	E	E		E	E
F	F	F	F		F	F
G	G	G	G		G	G
H	H	H	H		H	H
I	I	I	I		I	I
J	J	J	J		J	J
K	K	K	K		K	K
L	L	L	L		L	L
M	M	M	M		M	M
N	N	N	N		N	N
O	O	O	O		O	O
P	P	P	P		P	P
Q	Q	Q	Q		Q	Q
R	R	R	R		R	R
S	S	S	S		S	S
T	T	T	T		T	T
U	U	U	U		U	U
V	V	V	V		V	V
W	W	W	W		W	W
X	X	X	X		X	X
Y	Y	Y	Y		Y	Y
Z	Z	Z	Z		Z	Z

6. DATE OF BIRTH

Month	Day		Year	
JAN				
FEB	0	0	0	0
MAR	1	1	1	1
APR	2	2	2	2
MAY	3	3	3	3
JUN		4	4	4
JUL		5	5	5
AUG		6	6	6
SEP		7	7	7
OCT		8	8	8
NOV		9	9	9
DEC				

7. SEX
- MALE
- FEMALE

The Princeton Review®

Test 3 Start with number 1 for each new section.
If a section has fewer questions than answer spaces, leave the extra answer spaces blank.

Section 1—Reading

1. A B C D
2. A B C D
3. A B C D
4. A B C D
5. A B C D
6. A B C D
7. A B C D
8. A B C D
9. A B C D
10. A B C D
11. A B C D
12. A B C D
13. A B C D
14. A B C D
15. A B C D
16. A B C D
17. A B C D
18. A B C D
19. A B C D
20. A B C D
21. A B C D
22. A B C D
23. A B C D
24. A B C D
25. A B C D
26. A B C D
27. A B C D
28. A B C D
29. A B C D
30. A B C D
31. A B C D
32. A B C D
33. A B C D
34. A B C D
35. A B C D
36. A B C D
37. A B C D
38. A B C D
39. A B C D
40. A B C D
41. A B C D
42. A B C D
43. A B C D
44. A B C D
45. A B C D
46. A B C D
47. A B C D
48. A B C D
49. A B C D
50. A B C D
51. A B C D
52. A B C D

Section 2—Writing and Language Skills

1. A B C D
2. A B C D
3. A B C D
4. A B C D
5. A B C D
6. A B C D
7. A B C D
8. A B C D
9. A B C D
10. A B C D
11. A B C D
12. A B C D
13. A B C D
14. A B C D
15. A B C D
16. A B C D
17. A B C D
18. A B C D
19. A B C D
20. A B C D
21. A B C D
22. A B C D
23. A B C D
24. A B C D
25. A B C D
26. A B C D
27. A B C D
28. A B C D
29. A B C D
30. A B C D
31. A B C D
32. A B C D
33. A B C D
34. A B C D
35. A B C D
36. A B C D
37. A B C D
38. A B C D
39. A B C D
40. A B C D
41. A B C D
42. A B C D
43. A B C D
44. A B C D

The Princeton Review

Completely darken bubbles with a No. 2 pencil. If you make a mistake, be sure to erase mark completely. Erase all stray marks.

Test 3 Start with number 1 for each new section.
If a section has fewer questions than answer spaces, leave the extra answer spaces blank.

Section 3—Mathematics: No Calculator

1. A B C D
2. A B C D
3. A B C D
4. A B C D
5. A B C D
6. A B C D
7. A B C D
8. A B C D
9. A B C D
10. A B C D
11. A B C D
12. A B C D
13. A B C D
14. A B C D
15. A B C D

16.

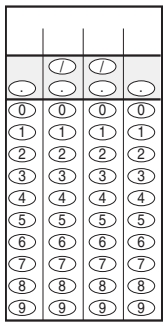

17.

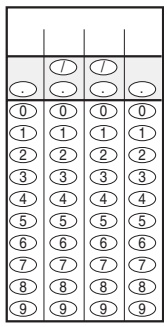

18.

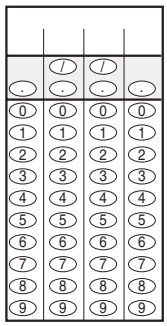

19.

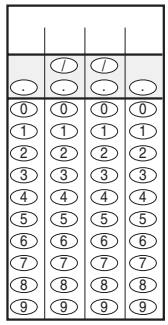

20.

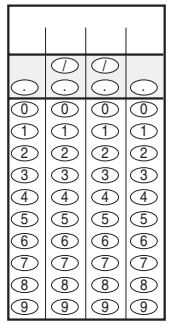

Section 4—Mathematics: Calculator

1. A B C D
2. A B C D
3. A B C D
4. A B C D
5. A B C D
6. A B C D
7. A B C D
8. A B C D
9. A B C D
10. A B C D
11. A B C D
12. A B C D
13. A B C D
14. A B C D
15. A B C D
16. A B C D
17. A B C D
18. A B C D
19. A B C D
20. A B C D
21. A B C D
22. A B C D
23. A B C D
24. A B C D
25. A B C D
26. A B C D
27. A B C D
28. A B C D
29. A B C D
30. A B C D

31.

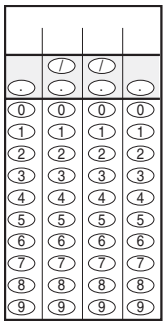

32.

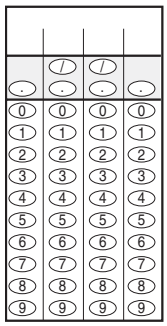

33.

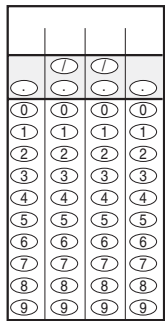

34.

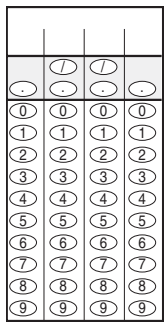

35.

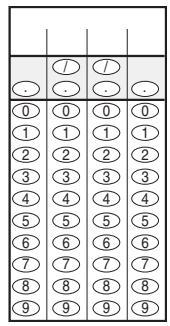

36.

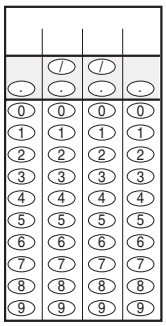

37.

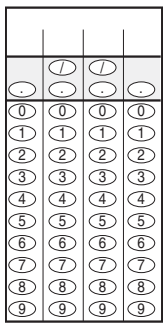

38.

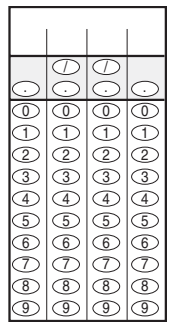

RAW SCORE CONVERSION TABLE SECTION AND TEST SCORES

Raw Score *(# of correct answers)*	Math Section Score	Reading Test Score	Writing and Language Test Score
0	200	10	10
1	200	10	10
2	210	10	10
3	230	11	10
4	240	12	11
5	260	13	12
6	280	14	13
7	290	15	13
8	310	15	14
9	320	16	15
10	330	17	16
11	340	17	16
12	360	18	17
13	370	19	18
14	380	19	19
15	390	20	19
16	410	20	20
17	420	21	21
18	430	21	21
19	440	22	22
20	450	22	23
21	460	23	23
22	470	23	24
23	480	24	25
24	480	24	25
25	490	25	26
26	500	25	26
27	510	26	27
28	520	26	28
29	520	27	28

Raw Score *(# of correct answers)*	Math Section Score	Reading Test Score	Writing and Language Test Score
30	530	28	29
31	540	28	30
32	550	29	30
33	560	29	31
34	560	30	32
35	570	30	32
36	580	31	33
37	590	31	34
38	600	32	34
39	600	32	35
40	610	33	36
41	620	33	37
42	630	34	38
43	640	35	39
44	650	35	40
45	660	36	
46	670	37	
47	670	37	
48	680	38	
49	690	38	
50	700	39	
51	710	40	
52	730	40	
53	740		
54	750		
55	760		
56	780		
57	790		
58	800		

Please note that the numbers in the table may shift slightly depending on the SAT's scale from test to test; however, you can still use this table to get an idea of how your performance on the practice tests will translate to the actual SAT.

CONVERSION EQUATION SECTION AND TEST SCORES

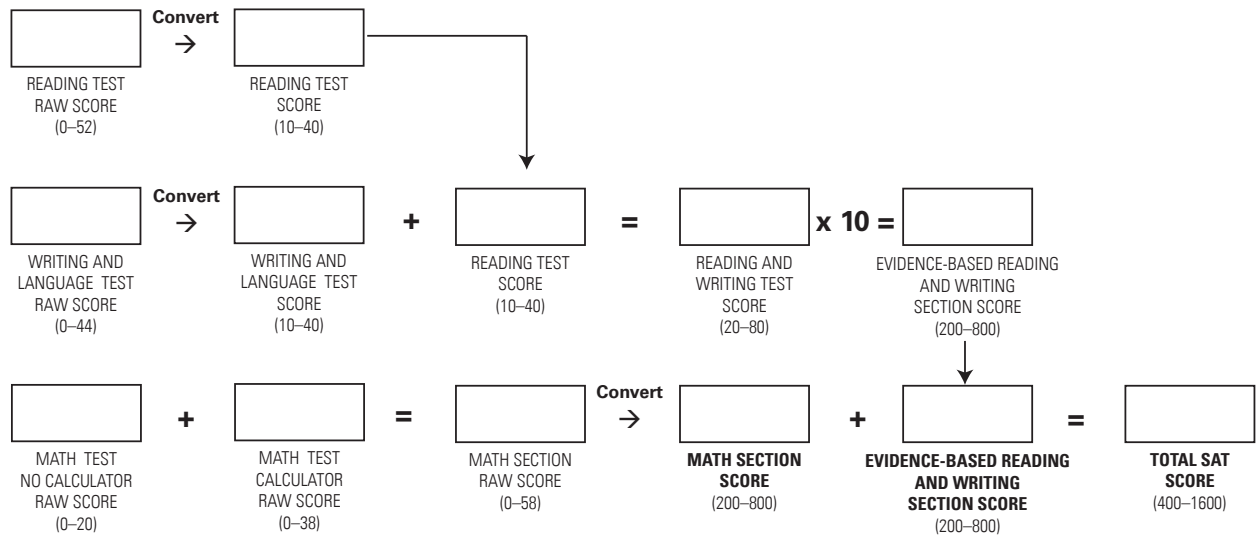